Best Seller

For 2025 Exam

OSWAAL BOOKS®

LEARNING MADE SIMPLE

COMPETENCY BASED ASSESSMENT (CBA) AS PER NEP 2020 & NCF 2023

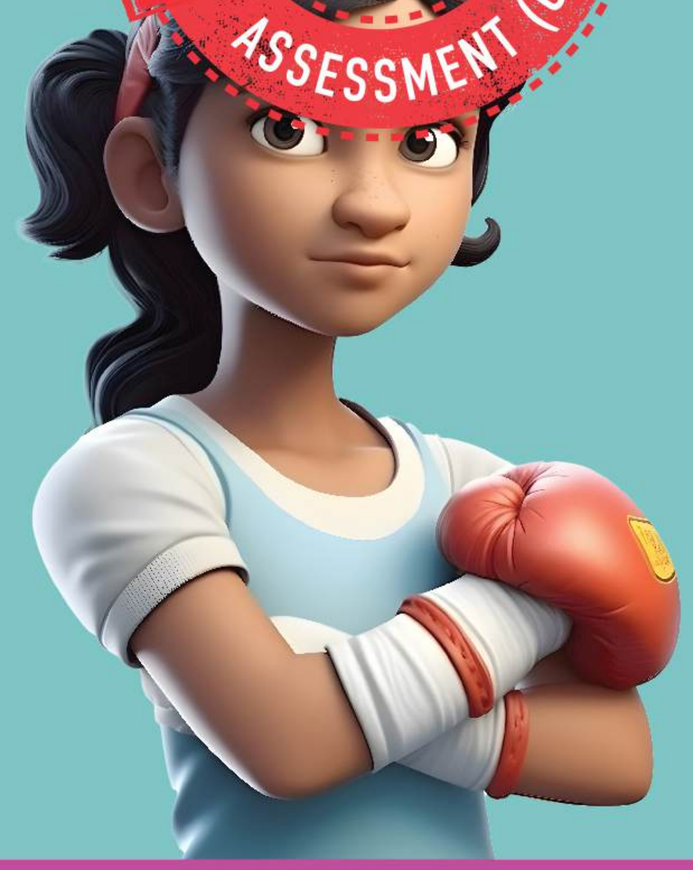

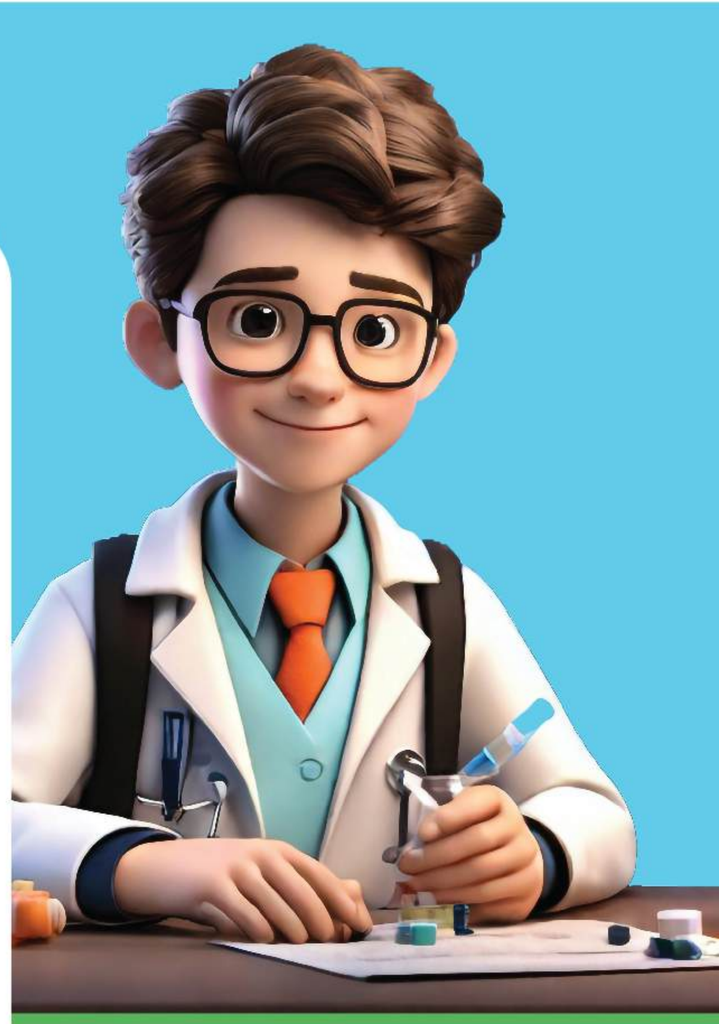

CBSE & NCERT

ONE FOR ALL

CLASS 10

WITH TOPIC-WISE NOTES

MATHEMATICS BASIC

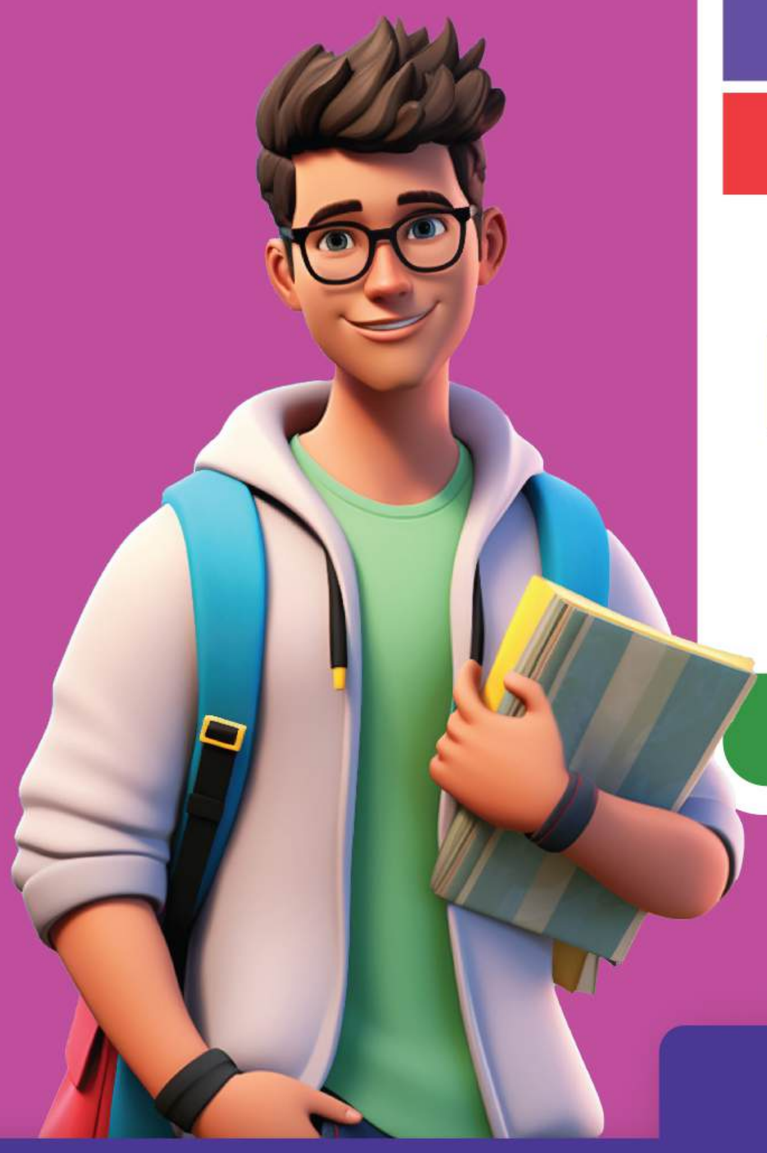

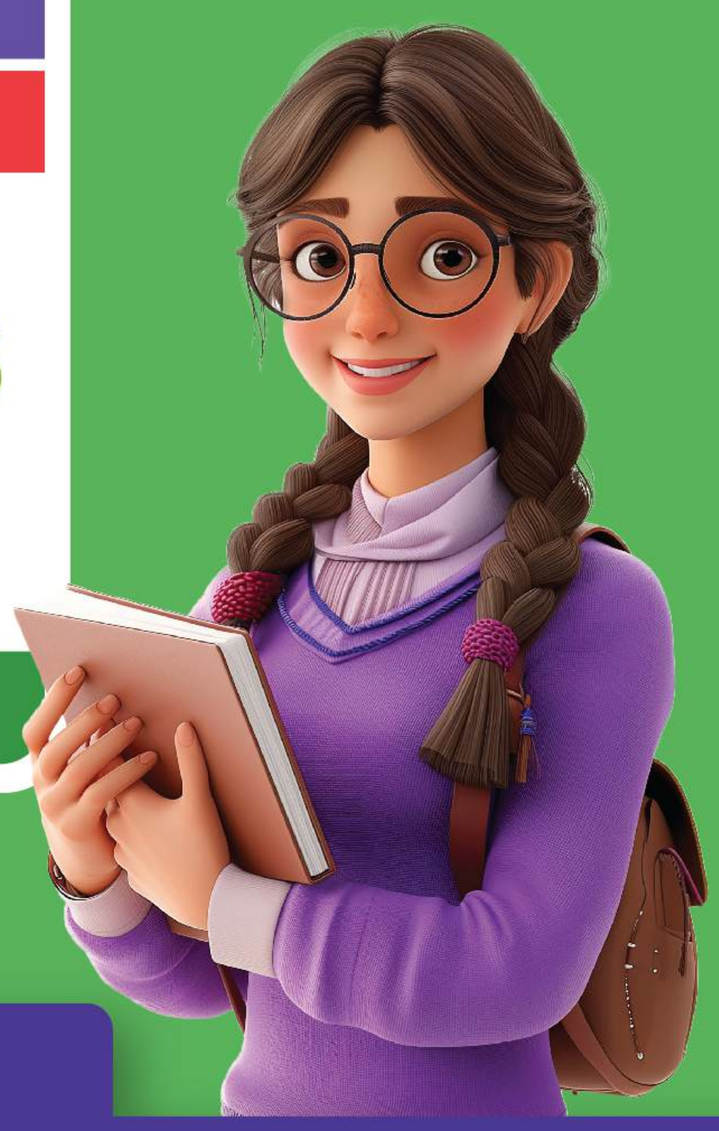

Strictly as per the Latest CBSE Circular & Syllabus released on 22nd Mar 2024 & 3rd Apr 2024(CBSE Cir. No. Acad-29/2024,30/2024)

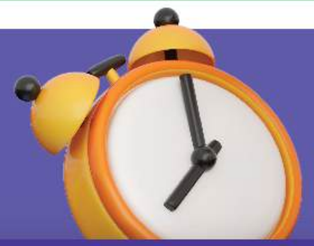

Your #UltimateStudyCompanion

NCERT Textbook & Exemplar
for Concepts Recall

Previous Years Questions
for Exam Trends Insights

Competency Based Questions
for Holistic Skill Development

NEP Compliance
with Artificial Intelligence & Art Integration

Best Seller

For 2025 Exam

OSWAAL BOOKS®

LEARNING MADE SIMPLE

COMPETENCY BASED ASSESSMENT (CBA) AS PER NEP 2020 & NCF 2023

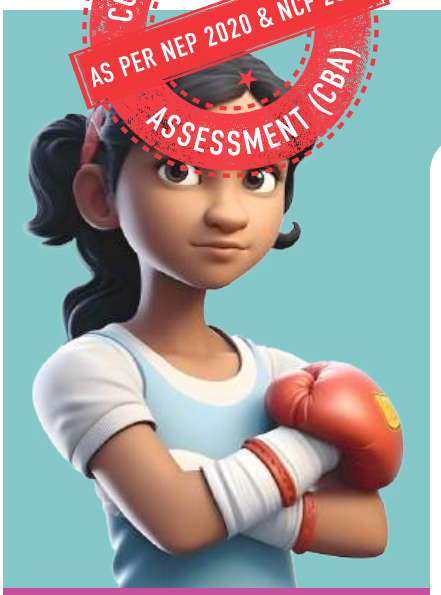

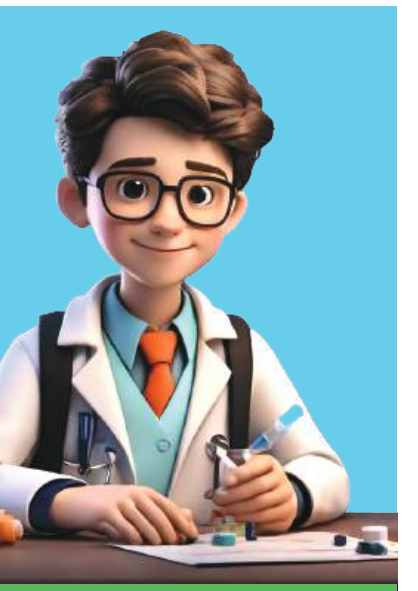

CBSE & NCERT

ONE FOR ALL

CLASS 10

WITH TOPIC-WISE NOTES

MATHEMATICS BASIC

Strictly as per the Latest CBSE Circular & Syllabus released on 22nd Mar 2024 & 3rd Apr 2024(CBSE Cir. No. Acad-29/2024,30/2024)

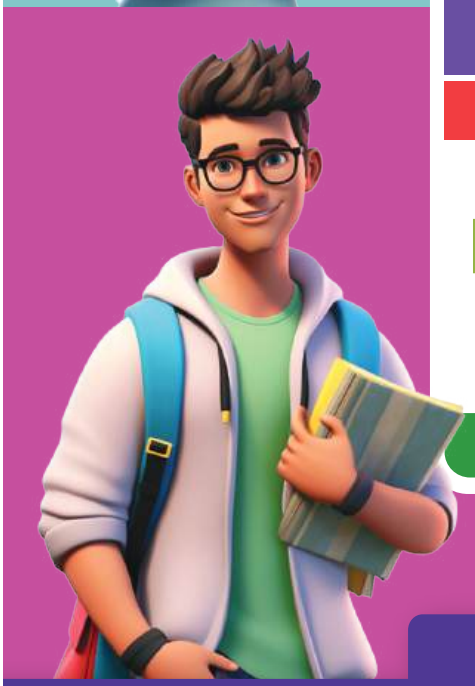

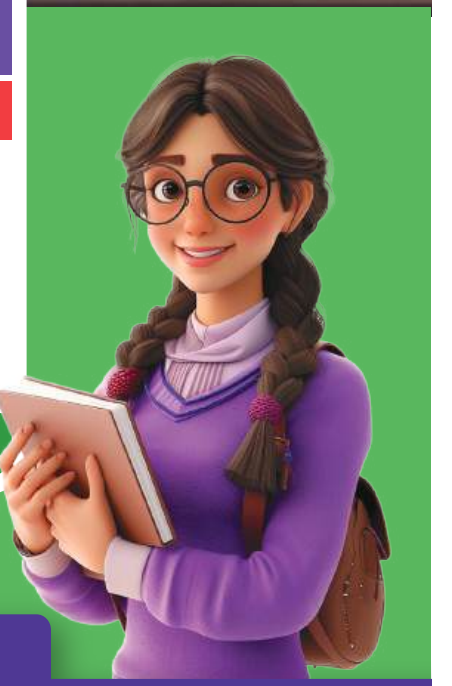

Your #UltimateStudyCompanion

NCERT Textbook & Exemplar for Concepts Recall

Previous Years Questions for Exam Trends Insights

Competency Based Questions for Holistic Skill Development

NEP Compliance with Artificial Intelligence & Art Integration

4th EDITION

YEAR 2024-25

ISBN "9789359581460"

SYLLABUS COVERED

CENTRAL BOARD OF SECONDARY EDUCATION
DELHI

COPYRIGHT RESERVED
BY THE PUBLISHERS

All rights reserved. No part of this book may be reproduced, stored in a retrieval system, or transmitted, in any form or by any means, without written permission from the publishers. The author and publisher will gladly receive information enabling them to rectify any error or omission in subsequent editions.

PUBLISHED BY

OSWAAL BOOKS & LEARNING PVT. LTD.

1/11, Sahitya Kunj, M.G. Road,
Agra - 282002, (UP) India

1010, Cambourne Business Centre
Cambridge, Cambridgeshire
CB 236DP, United Kingdom

0562-2857671

contact@oswaalbooks.com

www.OswaalBooks.com

DISCLAIMER

This book is published by Oswaal Books and Learning Pvt Ltd ("Publisher") and is intended solely for educational use, to enable students to practice for examinations/tests and reference. The contents of this book primarily comprise a collection of questions that have been sourced from previous examination papers. Any practice questions and/or notes included by the Publisher are formulated by placing reliance on previous question papers and are in keeping with the format/pattern/guidelines applicable to such papers.

The Publisher expressly disclaims any liability for the use of, or references to, any terms or terminology in the book, which may not be considered appropriate or may be considered offensive, in light of societal changes. Further, the contents of this book, including references to any persons, corporations, brands, political parties, incidents, historical events and/or terminology within the book, if any, are not intended to be offensive, and/or to hurt, insult or defame any person (whether living or dead), entity, gender, caste, religion, race, etc. and any interpretation to this effect is unintended and purely incidental. While we try to keep our publications as updated and accurate as possible, human error may creep in. We expressly disclaim liability for errors and/or omissions in the content, if any, and further disclaim any liability for any loss or damages in connection with the use of the book and reference to its contents".

Kindle Edition

Contents

- Latest CBSE Circular & Syllabus released on 22nd March & 3rd April 2024 for Academic Year 2024-25 (CBSE Cir. No. Acad 29/2024; 30/2024) 7 - 12
- CBSE Solved Board Paper 2024 (Delhi & Outside Delhi Sets) 17 - 48

I NUMBER SYSTEMS

1. Real Numbers 1 - 15
   - Self Assessment Paper – 1 16 - 17

II ALGEBRA

2. Polynomials 18 - 36
3. Pair of Linear Equations in Two Variables 37 - 66
4. Quadratic Equations 67 - 94
5. Arithmetic Progression 95 - 131
   - Self Assessment Paper – 2 132 - 133

III COORDINATE GEOMETRY

6. Coordinate Geometry 134 - 165
   - Self Assessment Paper – 3 166 - 168

IV GEOMETRY

7. Triangles 169 - 194
8. Circles 195 - 224
   - Self Assessment Paper – 4 225 - 227

V TRIGONOMETRY

9. Introduction to Trigonometry and Trigonometric Identities 228 - 261
10. Heights and Distances 262 - 289
    - Self Assessment Paper – 5 290 - 292

VI MENSURATION

11. Areas Related to Circles 293 - 313
12. Surface Areas and Volumes 314 - 337
    - Self Assessment Paper – 6 338 - 341

VII STATISTICS AND PROBABILITY

13. Statistics 342 - 374
14. Probability 375 - 396
    - Self Assessment Paper – 7 397 - 400
- Artificial Intelligence 401 - 416
- Art Integration 417 - 423

+ PRACTICE PAPERS

(As per Latest Board Sample Question Papers)

- Practice Paper-1 424 - 433
- Practice Paper-2 434 - 440

In each chapter, for better comprehension, questions have been categorized according to the typology issued by CBSE as follows :
R - Remembering, **U -** Understanding, **A -** Analysing, **Ap -** Applying, **C -** Creating, **E -** Evaluating.

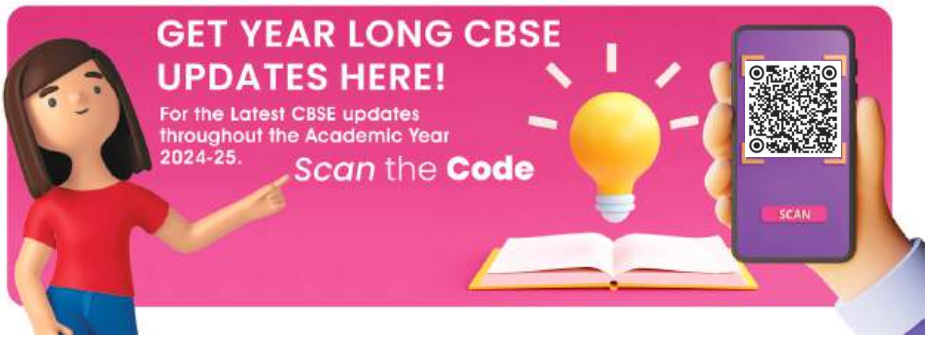

Abbreviations used - [AI] Academic Intelligence, **[OEB]** Oswaal Editorial Board

❑❑

Why ONE FOR ALL is your One Stop Resource to Excel in Exams?

"One For All" truly lives up to its name as the ultimate exam companion, encompassing everything you need for academic success. Every page is a springboard to your academic success. Seamlessly merging theory with real-world relevance, it empowers you to not just study for exams, but to conquer them with a blend of insight, confidence, and practical skill.

"One For All" ensures that every student can excel, regardless of their learning style or academic background. Say goodbye to exam stress and embrace a brighter academic future with One for All guiding your path.

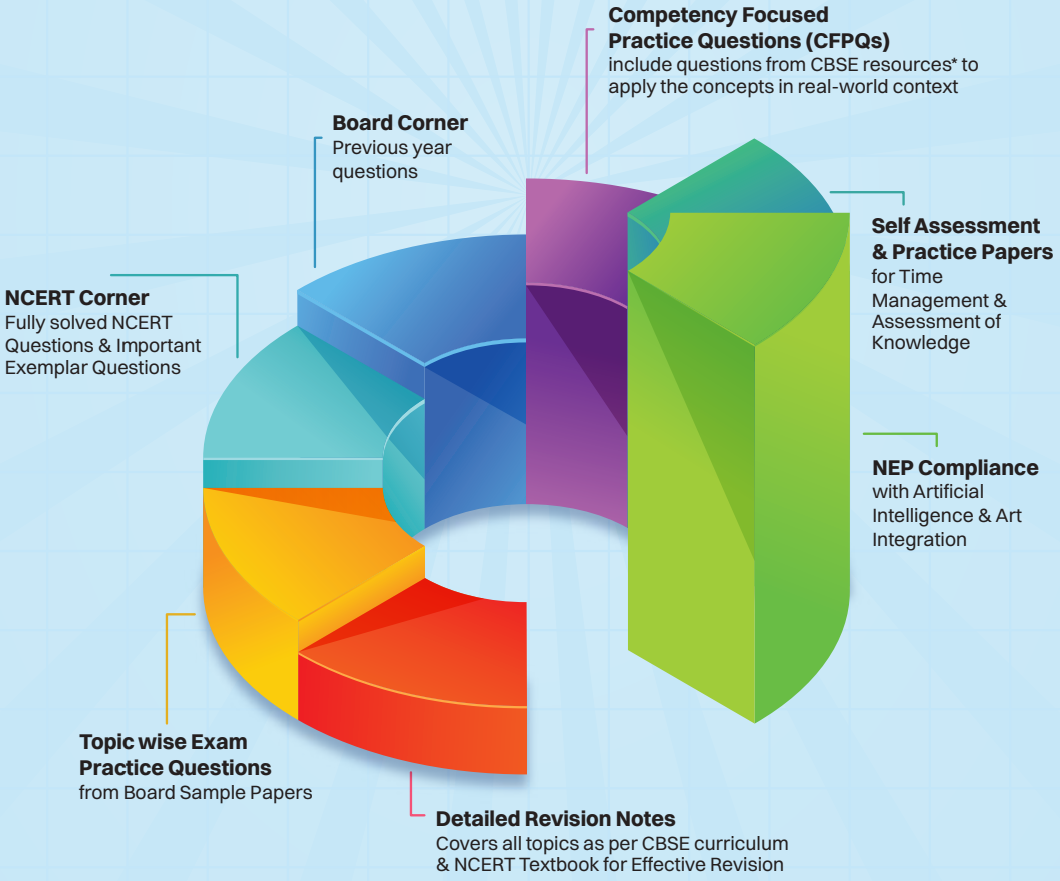

***CFPQ -** Competency Focused Practice Questions
SAS - Sri Aurobindo Society

Preface

Welcome to the vibrant world of CBSE One For All Class 10 – a meticulously crafted book tailored to match the pulse of the latest CBSE syllabus. Just as education constantly evolves, our commitment remains unwavering in furnishing students with the latest and most pertinent resources to thrive in their academic journey.

In this edition, we present a plethora of benefits designed to empower you in your quest for academic excellence:

1. **Extensive Theory Coverage:** Comprehensive **Chapterwise Theory, Mind Maps** and **Mnemonics** simplify even the most complex concepts.
2. **Exam Readiness:** Preparedness ensured with Previous Years' Questions, Board Marking Scheme and latest Typologies of Questions specified by the Board.
3. **Valuable Exam Insights:** Fully solved NCERT Textbook and Exemplar Questions offer insights beyond memorization.
4. **NEP Compliance:** Foster holistic development with Competency-Focused Practice questions **(CFPQ),** Artificial Intelligence & Art Integration
5. **On-Point Practice:** Enhance skills with Self-Assessment Questions and Practice Papers for confidence building.

As you embark on this educational journey with us, you'll find yourself armed with all the tools necessary to not just excel in your exams but also foster a deeper understanding and appreciation for the subjects you study.

So, dear students, buckle up and get ready for an exhilarating ride through the world of knowledge and discovery, with CBSE One for All by your side, there's no limit to what you can achieve.

May your academic journey be filled with success and discovery!

Team Oswaal Books

How to use this Book?

Chapter Navigation Tools

Syllabus

Prescribed by CBSE

Topic-wise & Concept-wise Segrigation

For focused and systematic study

Revision Notes

Chapter summary developed by Oswaal Experts

QR Codes

For concept videos

Mind Maps & Mnemonics

For better retention of concepts

Latest Typologies of Questions

Short & Long answer type questions

Competency focused Practice Questions

MCQs/ Case based/ Source based integrated questions

Previous Years' Board Papers

To decode the paper pattern

Academically Important Questions

To look out for highly expected questions for the upcoming exams

Concept Applied

To Recall the concepts for answering the questions

NCERT Corner & Exemplar

For Valuable Exam Insights

Self Assessment & Practice Papers

For chapter-wise assessments

Commonly Made Errors & Answering Tips

To write perfect answers

Additional Practice Questions

For better practice

CBSE Circular 2024-25

केन्द्रीय माध्यमिक शिक्षा बोर्ड
(शिक्षा मंत्रालय भारत सरकार के अधीन एक स्वायत्त संगठन)
CENTRAL BOARD OF SECONDARY EDUCATION
(An Autonomous Organisation Under the Ministry of Education, Govt. of India)

CBSE/ACADEMIC/JS(SG)/2024/ **3rd April, 2024**

Circular No. Acad-30/2024

All the Heads of Schools affiliated to CBSE

Subject : Assessment and Evaluation Practices of the Board for the Session 2024-25.

- The Board in accordance with National Education Policy, 2020 has taken multiple steps towards implementation of Competency Based Education in schools, ranging from aligning assessment to competencies, development of exemplar resources for teachers and students as well as continuous capacity building of the teachers etc. The main emphasis of the Board was to create an educational ecosystem that would move away from rote memorization and towards learning that is focused on developing the creative, critical and systems thinking capacities of students to meet the challenges of the 21st century.

- The Board has released guidelines vide Circular No. Acad- 05/2019 dated 18.01.2019; Circular No. Acad-11/2019 dated 06.03.2019; Circular No. Acad-18/2020 dated 16.03.2020; and Circular No. Acad-57/2022 dated 20.05.2022 to progressively align assessment to the vision of the NEP by including more competency-based questions in the Classes X and XII Board examinations.

- Appropriately, the Board is continuing with aligning of the assessments and evaluation practices with NEP- 2020 for the academic session 2024-2025. Consequently, in the forthcoming session, the percentage of Competency Based Questions that assess application of concepts in real-life situations included in the question papers of the Board is given as under:

(Dr. Joseph Emmanuel)
Director (Academics)

'शिक्षा सदन', 17 राऊज़ एवेन्यू, इंस्टीटूशनल एरिया, नई दिल्ली-110002
'Shiksha Sadan', 17, Rouse Avenue, Institutional Area, New Delhi – 110002
फोन/Telephone: 011-23212603 वेबसाइट/Website:http://cbseacademic.nic.in मेल/e-mail: directoracad.cbse@nic.in.

केन्द्रीय माध्यमिक शिक्षा बोर्ड
(शिक्षा मंत्रालय भारत सरकार के अधीन एक स्वायत्त संगठन)
CENTRAL BOARD OF SECONDARY EDUCATION
(An Autonomous Organisation Under the Ministry of Education, Govt. of India)

The changes for classes IX-XII year-end Board Examinations (2024-25)

(Classes IX-X)		
Particulars	**Academic Session 2023-24**	**Academic Session 2024-25** (No change from previous academic session)
Composition of question paper for year-end examination/ Board Examination (Theory)	• Competency Focused Questions in the form of MCQs/ Case Based Questions, Source-based Integrated Questions or any other type = 50% • Select response type questions (MCQ) = 20% • Constructed response questions (Short Answer/Long Answer Type Questions, as per existing pattern) = 30%	• Competency Focused Questions in the form of MCQs/Case Based Questions, Source-based Integrated Questions or any other type = 50% • Select response type questions (MCQ) = 20% • Constructed response questions (Short Answer/Long Answer Type Questions, as per existing pattern) = 30%
(Classes IX-XII)		
Particulars	**Academic Session 2023-24**	**Academic Session 2024-25**
Composition of question paper for year-end examination/ Board Examination (Theory)	• Competency Focused Questions in the form of MCQs/ Case Based Questions, Source-based Integrated Questions or any other type = 40% • Select response type questions (MCQ) = 20% • Constructed response questions (Short Answer Questions/Long Answer type Questions, as per existing pattern) = 40%	• Competency Focused Questions in the form of MCQs/ Case Based Questions, Source-based Integrated Questions or any other type = 50% • Select response type questions (MCQ) = 20% • Constructed response questions (Short Answer Questions/Long Answer type Questions, as per existing pattern) = 30%

Curriculum document released by the Board for the Academic Session 2024-25 and the Sample Question Papers may also be referred to for details of the QP design of individual subjects. Learning frameworks for various subjects for classes IX-XII are available at the link https://cbseacademic.nic.in for reference.

(Dr. Joseph Emmanuel)
Director (Academics)

CBSE Circular 2024-25

केन्द्रीय माध्यमिक शिक्षा बोर्ड
(शिक्षा मंत्रालय भारत सरकार के अधीन एक स्वायत्त संगठन)
CENTRAL BOARD OF SECONDARY EDUCATION
(An Autonomous Organisation Under the Ministry of Education, Govt. of India)

F.1001/CBSE-Acad/Curriculum/2024 **March 22, 2024**

Cir No: Acad-29/2024

All Heads of Institutions affiliated to CBSE

Subject : Secondary and Senior School Curriculum for the session 2024-25 and new textbooks to be published by NCERT for classes III and VI.

1. CBSE provides the annual curriculum for classes IX to XII containing academic content, syllabus for examinations with learning outcomes, pedagogical practices, and assessment guidelines.
2. It is imperative for schools to ensure adherence to the curriculum directives outlined in the initial pages of the curriculum document. Subjects should be taught in accordance with the prescribed curriculum, incorporating methodologies such as Multilingualism, Art-Integrated Education, Experiential Learning, and Pedagogical Plans, wherever feasible.
3. With the adoption of the National Curriculum Framework for School Education - 2023 by CBSE, schools are advised to align their practices with the recommendations delineated in NCF-SE-2023. This includes adherence to guidelines concerning content, pedagogical strategies, assessment methodologies, and other pertinent areas as communicated by the Board from time to time.
4. The National Council of Educational Research and Training (NCERT) has informed CBSE through a letter dated 18.03.2024 that new syllabi and textbooks for Grades 3 and 6 are currently under development and will soon be released. Consequently, Schools are advised to follow these new syllabi and textbooks for classes 3 and 6 in place of textbooks published by NCERT till the year 2023. Additionally, a bridge course for class 6, and concise guidelines for class 3 are being developed by NCERT for facilitating a seamless transition for students to new pedagogical practices and areas of study aligned with NCF-SE 2023. These resources will be disseminated to all the schools online once they are received from NCERT. The Board will also organize capacity building programs for School Heads and Teachers to orient them with the new teaching learning perspectives as envisioned in NEP-2020.
5. There will be no change in the Curriculum and textbooks for other classes for the academic year 2024-25 commencing from 1st April 2024.
6. Schools are requested to share the Curriculum 2024-25 available on Boards website www.cbseacademic.nic.in with all students and teachers. CBSE Curriculum for classes IX-XII 2024-25 can be accessed at the link-Secondary & Senior Secondary School Curriculum https://cbseacademic.nic.in/curriculum_2025.html .

(Dr. Joseph Emmanuel)
Director (Academics)

'शिक्षा सदन', 17 राऊज़ एवेन्यू, इंस्टीटूशनल एरिया, नई दिल्ली-110002
'Shiksha Sadan', 17, Rouse Avenue, Institutional Area, New Delhi – 110002
फोन/Telephone: 011-23212603 वेबसाइट/Website:http://cbseacademic.nic.in मेल/e-mail: directoracad.cbse@nic.in.

SYLLABUS 2024-25

MATHEMATICS (BASIC)-(Code No. 041)

(Issued by CBSE on 22nd March 2024)

Class-X-(Theory)

Unit No.	Unit Name	Marks
I	Number Systems	06
II	Algebra	20
III	Coordinate Geometry	06
IV	Geometry	15
V	Trigonometry	12
VI	Mensuration	10
VII	Statistics & Probability	11
	Total	**80**

UNIT I: NUMBER SYSTEMS

1. REAL NUMBERS (15) Periods

Fundamental Theorem of Arithmetic - statements after reviewing work done earlier and after illustrating and motivating through examples, Proofs of irrationality of $\sqrt{2}$, $\sqrt{3}$, $\sqrt{5}$.

UNIT II: ALGEBRA

1. POLYNOMIALS (8) Periods

Zeros of a polynomial. Relationship between zeros and coefficients of quadratic polynomials.

2. PAIR OF LINEAR EQUATIONS IN TWO VARIABLES (15) Periods

Pair of linear equations in two variables and graphical method of their solution, consistency/ inconsistency.

Algebraic conditions for number of solutions. Solution of a pair of linear equations in two variables algebraically - by substitution, by elimination. Simple situational problems.

3. QUADRATIC EQUATIONS (15) Periods

Standard form of a quadratic equation $ax^2 + bx + c = 0$, $(a \neq 0)$. Solutions of quadratic equations (only real roots) by factorization, and by using quadratic formula. Relationship between discriminant and nature of roots.

Situational problems based on quadratic equations related to day to day activities to be incorporated.

4. ARITHMETIC PROGRESSIONS (10) Periods

Motivation for studying Arithmetic Progression. Derivation of the nth term and sum of the first n terms of A.P. and their application in solving daily life problems.

UNIT III: COORDINATE GEOMETRY

1. COORDINATE GEOMETRY (15) Periods

Review : Concepts of coordinate geometry, graphs of linear equations. Distance formula. Section formula (internal division).

SYLLABUS 2024-25

UNIT IV: GEOMETRY

1. TRIANGLES (15) Periods

Definitions, examples, counter examples of similar triangles.

1. **(Prove)** If a line is drawn parallel to one side of a triangle to intersect the other two sides in distinct points, the other two sides are divided in the same ratio.
2. **(Motivate)** If a line divides two sides of a triangle in the same ratio, the line is parallel to the third side.
3. **(Motivate)** If in two triangles, the corresponding angles are equal, their corresponding sides are proportional and the triangles are similar.
4. **(Motivate)** If the corresponding sides of two triangles are proportional, their corresponding angles are equal and the two triangles are similar.
5. **(Motivate)** If one angle of a triangle is equal to one angle of another triangle and the sides including these angles are proportional, the two triangles are similar.

2. CIRCLES (10) Periods

Tangent to a circle at, point of contact

1. **(Prove)** The tangent at any point of a circle is perpendicular to the radius through the point of contact.
2. **(Prove)** The lengths of tangents drawn from an external point to a circle are equal.

UNIT V: TRIGONOMETRY

1. INTRODUCTION TO TRIGONOMETRY (10) Periods

Trigonometric ratios of an acute angle of a right-angled triangle. Proof of their existence (well defined); motivate the ratios whichever are defined at 0° and 90°. Values of the trigonometric ratios of 30°, 45° and 60°. Relationships between the ratios.

2. TRIGONOMETRIC IDENTITIES (15) Periods

Proof and applications of the identity $\sin^2 A + \cos^2 A = 1$. Only simple identities to be given.

3. HEIGHTS AND DISTANCES: (10) Periods

Angle of Elevation, Angle of Depression.

Simple problems on heights and distances. Problems should not involve more than two right triangles. Angles of elevation / depression should be only 30°, 45°, and 60°.

UNIT VI : MENSURATION

1. AREAS RELATED TO CIRCLES (12) Periods

Area of sectors and segments of a circle. Problems based on areas and perimeter / circumference of the above said plane figures. (In calculating area of segment of a circle, problems should be restricted to central angle of 60°, 90° and 120° only.

2. SURFACE AREAS AND VOLUMES (12) Periods

Surface areas and volumes of combinations of any two of the following: cubes, cuboids, spheres, hemispheres and right circular cylinders/cones.

UNIT VII : STATISTICS AND PROBABILITY

1. STATISTICS (18) Periods

Mean, median and mode of grouped data (bimodal situation to be avoided).

2. PROBABILITY (10) Periods

Classical definition of probability. Simple problems on finding the probability of an event.

❑❑

SYLLABUS 2024-25

MATHEMATICS-Basic

QUESTION PAPER DESIGN

CLASS – X (2024-25)

Time : 3 Hours **Max. Marks : 80**

S. No.	Typology of Questions	Total Marks	% Weightage (approx.)
1.	**Remembering :** Remembering: Exhibit memory of previously learned material by recalling facts, terms, basic concepts, and answers. Understanding: Demonstrate understanding of facts and ideas by organizing, comparing, translating, interpreting, giving descriptions, and stating main ideas	60	75
2.	**Applying:** Solve problems to new situations by applying acquired knowledge, facts, techniques and rules in a different way.	12	15
3.	**Analysing :** Examine and break information into parts by identifying motives or causes. Make inferences and find evidence to support generalizations **Evaluating :** Present and defend opinions by making judgments about information, validity of ideas, or quality of work based on a set of criteria. **Creating :** Compile information together in a different way by combining elements in a new pattern or proposing alternative solutions	8	10
	Total	**80**	**100**

INTERNAL ASSESSMENT	**20 Marks**
● Pen Paper Test and Multiple Assessment (5+5)	10 Marks
● Portfolio	05 Marks
● Lab Practical (Lab activities to be done from the prescribed books)	05 Marks

❑❑

Order Form

ONE FOR ALL OLYMPIADS (Multicolour)

Classes 1 to 5

Mathematics, English, Reasoning, General Knowledge, Science & Cyber

ONE FOR ALL WORKBOOKS CONCEPT-WISE (Multicolour)

Classes 1 to 5

Mathematics, English, General Knowledge, Science

NCERT WORKBOOKS (Multicolour / B&W)

Classes 1 - 5

English, Hindi, Mathematics & EVS

ONE FOR ALL OLYMPIADS

Classes 6 to 8

Mathematics, English, Reasoning, General Knowledge, Science & Cyber

NCERT & CBSE One For All Workbook

Classes 6 to 8

Mathematics, English, Science, Social Science, Hindi & Sanskrit

CBSE WorkBook Classes 9 & 10

English Lang. & Literature, Science, Social Science & Mathematics

CBSE & NCERT Laboratory Manual

Classes 6 - 12

Mathematics, Science, Physics, Chemistry & Biology

CBSE QUESTION BANKS (CHAPTER-WISE & TOPIC-WISE SOLVED PAPERS)

Classes 9 & 10

Hindi-A, Hindi-B, English Lang. & Lit. (With NCERT Workbook), Science, Mathematics, Social Science, Computer Applications, Sanskrit & English Communicative (With CBSE Textbook),

Classes 11 & 12

Hindi Core, English Core, Mathematics, Chemistry, Applied Mathematics, Biology, Physics, Accountancy, Economics, Business Studies, Geography, History, Political Science, Computer Science, Entrepreneurship, Informatics Practices, Physical Education, Sociology (For Class 12th Only), Psychology (For Class 12th Only)

NCERT EXEMPLAR PROBLEMS-SOLUTIONS (Hindi & English Medium)

Classes 9 - 12

Science, Mathematics, Physics, Chemistry, Biology, Mathematics, गणित, भौतिक विज्ञान, रसायन विज्ञान, जीव विज्ञान

NCERT Textbook Solutions

Classes 6 - 12

Science, Mathematics, Physics, Chemistry, Biology

NCERT TEXTBOOK+EXEMPLAR

Classes 6 - 12

Science, Mathematics, Physics, Chemistry, Biology

CBSE 10 PREVIOUS YEARS' SOLVED PAPERS

Class 10

English Lang. & Lit, Science, Social Science, Sanskrit Mathematics Standard & Computer Applications

Class 12

Science Stream (PCM)-(Chemistry, Physics, Mathematics & English Core), Science Stream (PCB)-(Chemistry, Physics, English Core & Biology) Commerce Stream- (Economics, Accountancy, Business Studies, Mathematics & English Core), Humanities Stream- (Geography, History, Political Science & English Core)

CBSE RMT FLASH CARDS

Class 10

Mathematics, English Lang. & Lit., Social Science & Science

CBSE ONE FOR ALL

Classes 6 - 8

English, Hindi, Mathematics, Science, Social Science & Sanskrit

Classes 9 & 10

Mathematics, English Lang. & Lit., Social Science, Science, Hindi-A, Hindi-B, Mathematics (Stand.) & Mathematics Basic

Class 12

English Core, Physics, Chemistry, Mathematics, Biology, Accoutancy, Business Studies & Economics

CBSE LMP-Last Minute Preparation System

Class 10

Combined (English Lang. & Lit., Science, Mathematics Standard & Social Science)

Class 12

Science (Physics, Chemistry, Mathematics, Biology & English Core) **Commerce** (Accountancy, Business Studies, Economics, Mathematics & English Core) **Humanities** (History, Geography, Political Science & English Core)

CBSE SAMPLE QUESTION PAPERS

Classes 9 & 10

Hindi-A, Hindi-B, English Lang. & Lit., Computer Appl., English Communicative, Mathematics, Science, Social Science, Sanskrit & Samajik Vigyan (For Class 10th Only)

Classes 11 & 12

Hindi Core, English Core, Mathematics, Applied Mathematics, Physics, Chemistry, Biology, Accountancy, Economics, Business Studies, Geography, History, Political Science, Computer Science, Informatics Practices, Physical Education, Entrepreneurship (For Class 12th Only), Psychology (For Class 12th Only) & Sociology (For Class 12th Only)

CBSE 20 Combined Sample Question Papers Classes 10 & 12

Science, Commerce & Humanities

Exam Preparation Books for Class 1 to 12 : CBSE, CISCE Boards & Karnataka Board | OLYMPIADS | JEE | NEET | CUET | NTSE | NDA | CDS | CAT | CTET | GATE | UPSC| RRB | BPSC | CLAT & AILET | UGC NET | NRA CET & more

We are available in all leading e-commerce platforms and all good bookstores.

OswaalBooks.com amazon.in Flipkart meesho JioMart snapdeal amazonkindle Google Play Books

NEP Derived Learning Resources Prescribed by CBSE for Year 2024-25

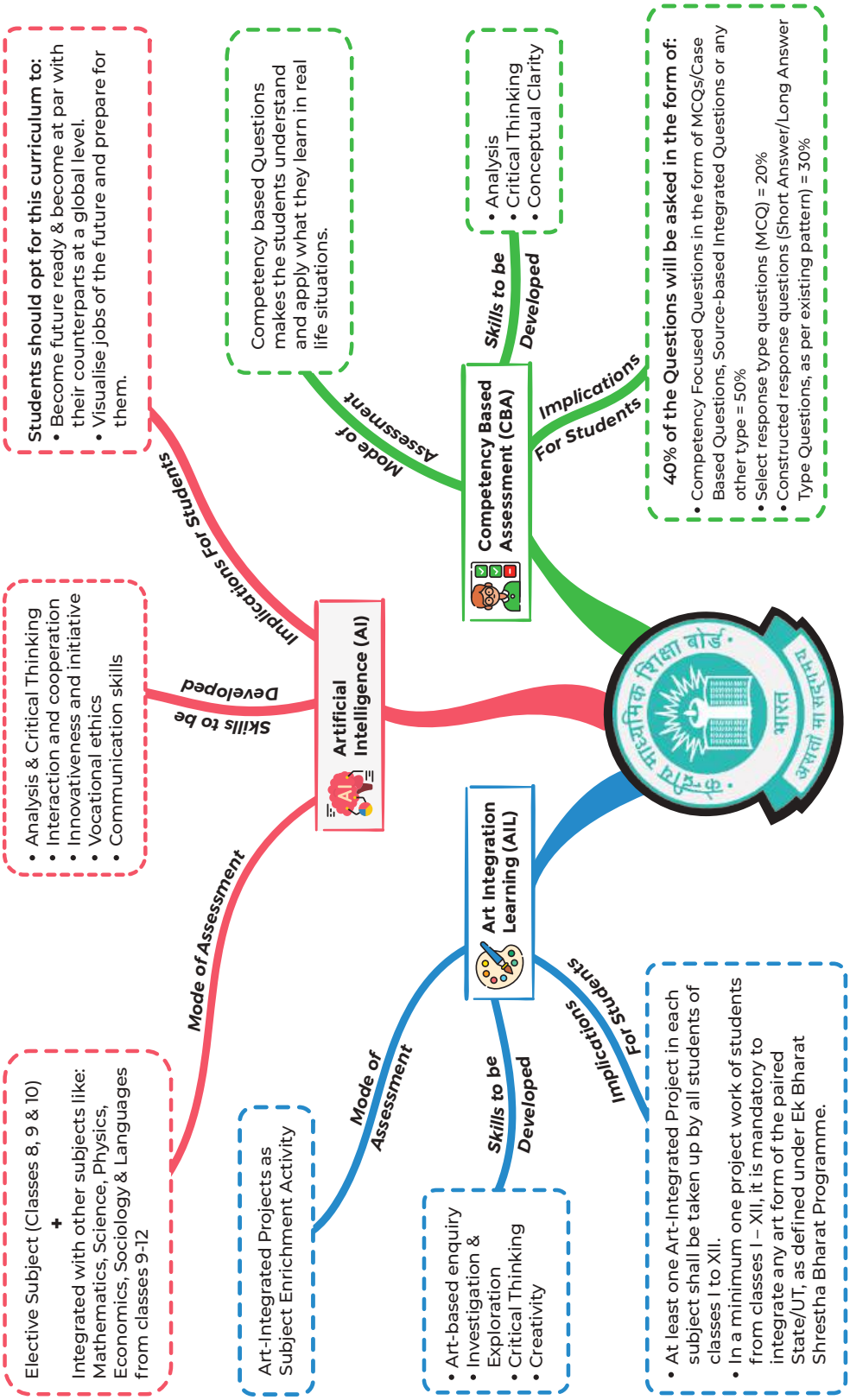

Exclusive School Books Suppliers

	ANDHRA PRADESH
VIJAYAWADA	Sri Vikas Book Centre, 9848571114, 9440715700, Sree Vidya Book Depot, 9491830839
	ASSAM
WEST KAMENG	Dutta Book Stall, 8729948473
	GUJRAT
RAJKOT	Royal Stationers, 9824207514
	KARNATAKA
BANGLORE	Satish Agencies, 8861630123
	MAHARASHTRA
JALNA	Anil Paper Mart, 9422722522, (02482) 230733
PUNE	Madhusheela Books & Stationery, 7875899892, Pravin Sales, 8888038889
	TAMIL NADU
CHENNAI	Bookmark-IT, 7305151653
	TELANGANA
HYDERABAD	Sri Balaji Book Depot , 9676996199, (040) 27613300
	WEST BENGAL
KOLKATA	United Book House, 9831344622

Our Distributors

	ANDHRA PRADESH
TIRUPATI	Sree Aditya Book Centre, 7013300914, 8332972720
VISAKHAPATHAM	JBD Educational, 9246632691, 9246633693, Sri Rajeshwari Book Link, 9848036014, Gupta Brothers Books, 0891- 2754454
NANDYAL	Madhu Traders, 9490516655
KAKINADA	Sudhita Book Centre, 9848241369
VIJAYAWADA	Akshaya Books Corner, 9666155555
	ANDAMAN & NICOBAR ISLAND
PORTBLAIR	Krishna Book Centre, 9474205570, Kumar Book Depot, 9932082455
	ARUNACHAL PRADESH
NAHARLAGUN	New Pothi Ghar, 8731832947
	ASSAM
GUWAHATI	Book Emporium, 9675972993, 6000763186, Ashok Publication, 7896141127, Kayaan Enterprises, (0361) 2630443, Orchid Book house, 9864624209, Newco, 9864178188
	BIHAR
PATNA	Nova Publisher & Distributors, (0612) 2666404, Shri Durga Pustak Mandir, 9334477386, Sharda Pustak Bhandar, 9334259293, Vikas Book Depot, 9504780402, Alka Book Agency, 9835655005, Gyan Ganga Limited, 9304826651, Rishu Pustak Bhandar, 8294576789, Sri Durga Pustak Mandir, 9334477386
MUZAFFARPUR	Pustak Bhandar, 7870834225
	CHATTISGARH
AMBIKAPUR	Saini Brothers, 9425582561, M.P Department Stores, 9425254264
BOKARO	Bokaro Student Friends Pvt. Ltd, Bokaro, 7277931285
BHILAI	Anil Book Depot, 9425234260
DURG	Bhagwati Bhawani Book Depot, 0788-2327620, 9827473100
RAIPUR	Shri Ramdev Traders, 9981761797, Gupta Pustak Mandir, 7974220323, Anil Publication, 9691618258/7999078802
RAIGARH	Sindhu Book Deopt, 9981935763
	DELHI
DELHI	Mittal Books, (011) 23288887, 9899037390, Singhania Book & Stationer, 9212028238, A One Books, New Delhi, 8800497047, Radhey Book Depot, 9818314141, Batheja Super Store, 9871833924, 9811182352, Zombozone, 9871274082, LDS Marketing, 9811182352/9999353491, R.D. Chawla & Sons, 9810045752
	GUJARAT
AHMEDABAD	Patel Book Agencies, 9898184248, 9824386112, 9825900335, Zaveri Agency, 9979897312, 9979890330, Hardik Book Agency, 9898618613, Shalibhadra Stationers, 9904477855
BHAVNAGAR	Samir Book Stall, Bhavnagar 9586305305, 7825658466
DAHOD	Collegian Book Corner, 9925501981
VAPI	Goutam Book Sellers, 9081790813
VALSAD	Mahavir Stationers, 9429474177
NAVSARI	College Store, 9825099121
SURAT	Shopping Point, 9824108663
VADODARA	Umakant Book Sellers & Stationer, 6359396370, Nilesh Book Centre, 9924458748
	HARYANA
ROHTAK	Manish Traders, 9812556687, Swami Kitab Ghar, 9355611088, Babu Ram Pradeep Kumar, 9813214692
REWARI	Sanjay book depot, 9255447231
BALLABGARH	Kashi Ram Kishan lal, 9289504004, 8920567245
HISAR	Natraj Book Distributors, 7988917452
BHUNA	Khurana Book Store, 9896572520
KAITHAL	Naveen Book Depot, 9466421630
	JAMMU & Kashmir
	Sahitya Sangam, 9419190177, Black And White, 9906668028
	JHARKHAND
BOKARO	Bokaro Student Friends Pvt. Ltd. (0654) 2233094, 7360021503, Bharati Bhawan Agencies, 06542-265302, 9431740797
DEOGHAR	Navyug Sahitya Mandir, 9031917035
RANCHI	Crown Book Distributor & Publishers, (0651) 2213735, 9431173904, Pustak Mandir, 9431115138, Agarwal Book Depot, 9334869210
DUMKA	Vidyarthi Pustak Bhandar, 9431310228
	KARNATAKA
HUBLI	Renuka Book Distributor, (0836) 2244124, Vidyamandir Book Distributors, 9980773976
BANGLORE	Krishna book house, 9739847334, Hema Book Stores, 9986767000, Sapna Book House Pvt. Ltd., 9980513242, Sree Sai Ram Book Traders, 9738881088
INDORE	Bhaiya Industries, 9893326853, Sushil Prakashan, (0731) 2503333, 2535892, 9425322330, Bhaiya Store, 9425318103, Arun Prakashan, 9424890785, Bhaiya Book Centre, 9424081874, Seva Suppliers, 9826451052, S.P. & Publication, 7000025933
JABALPUR	Vinay Pustak Sadan, 8962362667, Anand Books and Stationers, 9425323508
SAGAR	Princi Book Depot, Sagar, 9977277011
KATNI	Shri Mahavir Agency, 9425363412
UJJAIN	Shreenath Book Depot, 9827544045
BHOPAL	Gupta Brother, 9644482444
	MAHARASHTRA
AMRAVATI	Delta Pen House, 9890350073
PUNE	Natraj Book Depot, (020) 24485054, 9890054092, Vikas Book House, 9921331187, Pravin Sales, 9890683475, New Saraswati Granth Bhandar, 9422323859, Akshar Books & Stationary, 7385089789, Vardhaman Educational, 9860574354, Yash Book Centre, 9890156763, Pragati Book Centre, 9850039311, Pravin Sales, 9850039311, Sai Book Collection, 9623224343 Yash Agencies, 9850956542
AURANGABAD	Shree Sainath Agencies, 7350294089, Maya Book Centre, 9372360150
BEED	Adarsh Book Depot, 9860374645
MUMBAI	Vidyarthi Sales Agencies, 9819776110, New Student Agencies, 7045065799, Shivam Books & Stationery, 8619805332
JALGAON	Sharma Book Depot & Stat. 9421393040
LATUR	Yash Book House, 9637936999, Shri Ganesh Pustakalay, 9730172188
KOLHAPUR	Granth the Book World, 9922295522
NAGPUR	Laxmi Pustakalay and Stationers, (0712) 2727354, Vijay Book Depot, 9860122094 Renuka Book Distributor, 9765406133, Novelty Book Depot, 9657690220, Karamveer Book Depot, 9923966466, Arun Book & Stationers, 9423110953, Shree Mahalaxmi Pustakalaya, 7507099360
NANDED	Abhang Pustakalaya, 9823470756/9175940756, Unique Book Depot, 7507448655
NASHIK	Rahul Book Centre, 9970849681, New India Book House, 9623123458
DHULE	Navjeevan Book Stall, 7020525561
YAVATMAL	Shri Ganesh Pustkalaya, 9423131275
VASAI	Prime Book Centre, Vasai, 9890293662
	ODISHA
CUTTACK	A. K. Mishra Agencies, 9437025991, 9437081319
SAMBALPUR	Maa Saraswati Pustak Bhandar, 9776597739
BHUBANESHWAR	M/s Pragnya, 8847888616, 9437943777, Padmalaya, 9437026922, Bidyashree, 9937017070, Books Godown, 7894281110
BARIPADA	Trimurti Book World, 9437034735
KEONJHAR	Students corner, 7008435418
KORAPUT	Ambica Book Centre, 7008585008
	PUNJAB
AMBALA	Bharat Book Depot, 7988455354
PATIALA	Goel Sons, 9463619978, Adarsh Enterprises, 9814347613
JALANDHAR	Cheap Book Store, 9872223458, 9878258592, City Book Shop, 9417440753, Subhash Book Depot, 9876453625, Paramvir Enterprises, 9878626248, Gaurav Book world, 9478821183
NABHA	Khanna Book Depot, 9814309320
FEROZPUR	Sita Ram book Depot, 9463039199, 7696141911
LUDHIANA	Amit Book, 9815807871, Gupta Brothers, 9888200206, Bhatia Book Centre, 9815277131, Amit Book Depot, 9815807871
CHANDIGARH	Mohindra Book Depot, 9814920226
	RAJASTHAN
AJMER	Laxmi General Store, Ajmer, 0145- 2428942 9460652197
KOTA	Vardhman Book Depot, 9571365020, 8003221190 Raj Traders, 9309232829
BHILWARA	Nakoda Book Depot, (01482) 243653, 9214983594,
BHIWADI	Alankar Book Depot, 9414707462
JAIPUR	Ravi Enterprises, 9829060694, Saraswati Book House, (0141) 2610823, 9829811155, Goyal Book Distt., 9460983939, 9414782130
UDAIPUR	Sunil Book Store, 9828682260, OP Book Stall, 9887955068
JODHPUR	Second Hand Book Stall, 9460004745, Kitab Mahal, 9460957875
	TRIPURA
AGARTALA	BookS Corner, 8794894165, 8984657146, Book Emporium, 9089230412
	TAMIL NADU
VILLUPURAM	Book Park, 9994445135
COIMBATORE	Majestic Book House, (0422) 2384333, CBSC Book Shop, 9585979752
CHENNAI	Arraba Book Traders, (044) 25387868, 9841459105, M.R. Book Store (044) 25364596, Kalaimagal Store, (044) 5544072, 9940619404, Vijaya Stores, 9381037417, Bookmark

4005

Exclusive School Books Suppliers

BELLERI	Hema Book World, (Chamrajpet) () 080-40905110, 9945731121
	KERALA
ERNAKULAM	Academic Book House, (0484) 2376613, H & C Store, 9864196344, Surya Book House, 9847124217, 9847238314, Asad Book Centere
KOTTAYAM	Book Centre, (0481) 2566992
TRIVANDRUM	Academic Book House, (0471) 2333349, 9447063349, Ponni Book Stall, 9037591721
CALICUT	Aman Book Stall, (0495) 2721282,
KOZHIKODE	T.B.S. Publishers Distributors, 7559822223
	MADHYA PRADESH
	Pustak Bhawan, 8982150100
GWALIOR	Agarwal Book Depot, 9425116210
NEEMUCH	Old & New Book Centre, 9827075062
	TELANGANA
HYDERABAD	Sri Balaji Book Depot, (040) 27613300, 9866355473, Shah Book House, 9849564564
	Vishal Book Distributors, 9246333166, Himalaya Book World, 7032578527, Unique Book World, 9963698441
	UTTARAKHAND
DEHRADUN	Inder Book Agencies, 9634045280, Amar Book Depot , 8130491477, Goyal Book Store, 9897318047, New National Book House, 9897830283/9720590054
MUSSORIE	Ram Saran Dass Chanda kiran, 0135-2632785, 9761344588
	UTTAR PRADESH
AGRA	Sparsh Book Agency, 9412257817, Om Pustak Mandir, (0562) 2464014, 9319117771, Sanjay Publication, 8126699922 Arti book centre, 8630128856, Panchsheel Books, 9412257962, 9149081912
LAKHIMPUR KHERI	Universal Book Centre, 9838681025
ALLAHABAD	Mehrotra Book Agency, (0532) 2266865, 9415636890
AZAMGARH	Sasta Sahitya Bhandar, 9450029674
ALIGARH	K.B.C.L. Agarwal, 9897124960, Shaligram Agencies, 9412317800,
	New Vimal Books, 9997398868, T.I.C Book centre, 9808039570
BULANDSHAHAR	Rastogi Book Depot, 9837053462/9368978202
BALRAMPUR	Universal Book Center, 8933826726
BAREILLY	Siksha Prakashan, 9837829284, Deepak Book Depot 9837027416
HARDOI	Mittal Pustak Kendra, 9838201466
GOLAGOKARN-NATH	Halan Book Depot, 8400894545
BALIA	Vidya Kendra, 9415281234

	It-Books & Stat. Store, 7305151653, M.K. Stores, 9840030099, Tiger Books Pvt. Ltd., 9710447000, New Mylai Stationers, 9841313062, Prince Book House, Chennai, 0444-2053926, 9952068491, S K Publishers & Distributors, 9789865544, Dharma Book Shop, 8667227171
PUDUCHERRY	Sri Lakshmi Book Seller, 7871555145
SALEM	Pattu book centre, 9894816280, Selem Book House, 9487724584
TRICHY	P.R.Sons Book Seller, 9443370597, Rasi Publication, 9894816280
THENI	Maya Book Centre, 9443929274
MADURAI	Selvi Book Shoppe, 9843057435, Jayam Book Centre, 9894658036
VELLORE	G.K book centre and collections, 9894517994
NAJIBABAD	Gupta News Agency, 8868932500
DHAMPUR	Ramkumar Mahaveer Prasad, 9411942550
GORAKHPUR	Central Book House, 9935454590, Friends & Co., 9450277154, Dinesh book depot, 9125818274, Friends & Co., 9450277154, Dwivedi Brothers, 8299684731, Vidyarthi Sahitya Bhandar, 6394026706
JHANSI	Bhanu Book Depot, 9415031340
KANPUR	Radha News Agency, 8957247427, Raj Book Dist., 9235616506, H K Book Distributors, 9506033137/9935146730
LUCKNOW	Vyapar Sadan, 7607102462, Om Book Depot, 7705871398, Azad Book Depot Pvt. Ltd., 7317000250, Book Sadan, 9839487327, Rama Book Depot (Retail), 7355078254
	Ashirwad Book Depot, 9235501197, Book.com, 7458922755, Universal Books, 9450302161, Sheetla Book Agency, 9235832418, Vidyarthi Kendra Publisher & Distributor Pvt Ltd, (Gold), 9554967415, Tripathi Book House, 9415425943, Navyug Book Agencies, 8073564410, Asha Books Pvt. Ltd., 9415002443
MEERUT	Ideal Book Depot, (0121) 4059252, 9837066307
NOIDA	Prozo (Global Edu4 Share Pvt. Ltd), 9318395520, Goyal Books Overseas Pvt.Ltd., 1204655555 9873387003, Crackon India Private Limited, 8447301092
PRAYAGRAJ	Kanhaiya Pustak Bhawan, 9415317109
MAWANA	Subhash Book Depot, 9760262264
RENUKOOT	Om Stationers, 7007326732
SHAHJAHANPUR	New Rastogi Book Seller, 9935395062
	WEST BENGAL
KOLKATA	Oriental Publishers & Distributor (033) 40628367, Katha 'O' Kahini, (033) 22196313, 22419071, Saha Book House, (033), 22193671, 9333416484,
	United Book House, 9831344622, Bijay Pustak Bhandar, 8961260603, Shawan Books Distributors, 8336820363, Krishna Book House, 9123083874
NORTH DINAJPUR	Sarkar Book Suppliers, 9830949359
COOCH BEHAR	S.B. Book Distributor, Cooch behar, 9002670771
KHARAGPUR	Subhani Book Store, 9046891334
SILIGURI	Agarwal Book House, 9832038727, Modern Book Agency, 8145578772, Novelty Books, 7797938077
DINAJPUR	Krishna Book House, 9434394212
MURSHIDABAD	New Book House, 8944876176, 9434013126

CBSE EXAMINATION PAPER- 2024
MATHEMATICS BASIC (THEORY)
Class-10th
(Solved)
(Delhi & Outside Delhi Sets)

Maximum Marks: 80
Time allowed: Three hours

General Instructions:
Read the following instructions carefully and follow them:

1. *This question paper contains **38** questions. **All** questions are compulsory.*
2. *Question paper is divided into **FIVE** sections - **SECTION A, B, C, D** and **E**.*
3. ***In section A,** question number **1** to **18** are multiple choice questions (MCQs) and question number **19** and **20** are Assertion - Reason based questions of **1** mark each.*
4. ***In section B,** question number **21** to **25** are very short answer (VSA) type questions of **2** marks each.*
5. ***In section C,** question number **26** to **31** are short answer (SA) type questions carrying **3** marks each.*
6. ***In section D,** question number **32** to **35** are long answer (LA) type questions carrying **5** marks each.*
7. ***In section E,** question number **36** to **38** are **case-based integrated units** of assessment questions carrying **4** marks each. Internal choice is provided in **2** marks question in each case study.*
8. *There is no overall choice. However, an internal choice has been provided in **2** questions in **Section B, 2** questions in **Section C, 2** questions in **Section D** and **3** questions in **Section E.***
9. *Draw neat figures wherever required. Take $\pi = 22/7$ wherever required if not stated.*
10. *Use of calculators is **NOT allowed.***

Delhi Set-1 **430/1/1**

SECTION A - 20 MARKS

Q. No. 1 to 20 are multiple Choice Questions of 1 mark each.

1. For what value of k, the product of zeroes of the polynomial $kx^2 - 4x - 7$ is 2? **1**

(a) $-\frac{1}{14}$ **(b)** $-\frac{7}{2}$

(c) $\frac{7}{2}$ **(d)** $-\frac{2}{7}$

2. In an A.P., if $a = 8$ and $a_{10} = -19$,then value of d is: **1**

(a) 3 **(b)** $-\frac{11}{9}$

(c) $-\frac{27}{10}$ **(d)** -3

3. The mid-point of the line segment joining the points$(-1,3)$ and $(8, \frac{3}{2})$ is: **1**

(a) $\left(\frac{7}{2},-\frac{3}{4}\right)$ **(b)** $\left(\frac{7}{2},\frac{9}{2}\right)$

(c) $\left(\frac{9}{2},-\frac{3}{4}\right)$ **(d)** $\left(\frac{7}{2},\frac{9}{4}\right)$

4. If $\sin\theta = \frac{1}{3}$, then $\sec\theta$ is equal to: **1**

(a) $\frac{2\sqrt{2}}{3}$ **(b)** $\frac{3}{2\sqrt{2}}$

(c) 3 **(d)** $\frac{1}{\sqrt{3}}$

5. HCF (132,77)is : **1**

(a) 11 **(b)** 77

(c) 22 **(d)** 44

6. If the roots of quadrayic equation $4x^2 - 5x + k = 0$ are real and equal , then value of k is: **1**

(a) $\frac{5}{4}$ **(b)** $\frac{25}{16}$

(c) $-\frac{5}{4}$ **(d)** $-\frac{25}{16}$

7. If probability of winning a game is p, then probability of losing the game is: **1**

(a) $1+p$ **(b)** $-p$

(c) $p-1$ **(d)** $1-p$

8. The distance between the points $(2, -3)$ and $(-2, 3)$is: **1**

(a) $2\sqrt{13}$ units **(b)** 5 units

(c) $13\sqrt{2}$ units **(d)** 10 units

9. For what value of θ, $\sin^2\theta+\sin\theta+\cos^2\theta$ is equal to 2 ? **1**

(a) 45° **(b)** 0°

(c) 90° **(d)** 30°

10. A card is drawn from a well shuffled deck of 52 playing cards. The probability that drawn card is a red queen , is: **1**

(a) $\frac{1}{13}$ **(b)** $\frac{2}{13}$

(c) $\frac{1}{52}$ **(d)** $\frac{1}{26}$

11. If a certain variable x divides a statistical data arranged in order into two equal parts, then the value of x is called the: **1**

(a) mean of the data **(b)** median

(c) mode **(d)** range

12. The radius of a sphere is $\frac{7}{2}$ cm . The volume of the sphere is: **1**

(a) $\frac{231}{3}$ cu cm **(b)** $\frac{539}{12}$ cu cm

(c) $\frac{539}{3}$ cu cm **(d)** 154 cu cm

13. The mean and median of a statistical data are 21 and 23 respectively. The mode of the data is: **1**

(a) 27 **(b)** 22

(c) 17 **(d)** 23

14. The height and radius of a right circular cone are 24 cm and 7 cm respectively. The slant height of the cone is: **1**

(a) 24 cm **(b)** 31 cm

(c) 26 cm **(d)** 25 cm

15. If one of the zeroes of the quadratic polynomial $(\alpha-1)x^2+\alpha x+1$ is –3, then the value of α is: **1**

(a) $-\frac{2}{3}$ **(b)** $\frac{2}{3}$

(c) $\frac{4}{3}$ **(d)** $\frac{3}{4}$

16. The diameter of a circle is of length 6 cm. If one end of the diameter is (–4,0), the other end on x-axis is at: **1**

(a) (0,2) **(b)** (6,0)

(c) (2,0) **(d)** (4,0)

17. The value of k for which the pair of linear equations $5x+2y-7=0$ and $2x+ky+1=0$ don't have a solution, is: **1**

(a) 5 **(b)** $\frac{4}{5}$

(c) $\frac{5}{4}$ **(d)** $\frac{5}{2}$

18. Two dice are rolled together. The probability of getting a double is: **1**

(a) $\frac{2}{36}$ **(b)** $\frac{1}{36}$

(c) $\frac{1}{6}$ **(d)** $\frac{5}{6}$

19. Directions: In Q. No. 19 and 20, a statement of Assertion (A) is followed by a statement of Reason (R). Select the correct option from the following options:

(a) Both, Assertion (A) and Reason (R) are true. Reason (R) explains Assertion (A) completely.

(b) Both, Assertion (A) and Reason (R) are true. Reason (R) does not explain Assertion (A).

(c) Assertion (A) is true but Reason (R) is false.

(d) Assertion (A) is false but Reason (R) is true.

19.

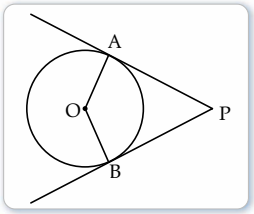

Assertion (A): If PA and PB are tangents drawn to a circle with centre O from an external point P, then the quadrilateral OAPB is a cyclic quadrilateral.

Reason (R): In a cyclic quadrilateral, opposite angles are equal. **1**

20. Assertion (A): Zeroes of a polynomial $p(x)=x^2-2x-3$ are –1 and 3.

Reason (R): The graph of polynomial $p(x)=x^2-2x-3$ intersects x-axis at (–1, 0) and (3, 0). **1**

SECTION B

Q. No. 21 to 25 are Very Short Answer Questions of 2 marks each.

21.

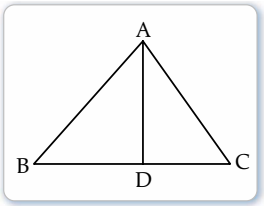

D is a point on the side BC of ΔABC such that ∠ADC = ∠BAC. Show that $AC^2 = BC \times DC$. **2**

22. (A) Solve the following pair of linear equations for x and y algebraically: $x+2y=9$ and $y-2x=2$ **2**

OR

(B) Check whether the point (–4, 3) lies on both the lines represented by the linear equations $x+y+1=0$ and $x-y=1$. **2**

23 . (A) Prove that $6-4\sqrt{5}$ is an irrational number, given that $\sqrt{5}$ is an irrational number. **2**

OR

(B) Show that $11 \times 19 \times 23+3 \times 11$ is not a prime number. **2**

24. Evaluate: sin A cos B + cos A sin B, if A = 30° and B = 45°. **2**

25. A bag contains 4 red, 5 white and some yellow balls. If probability of drawing a red ball at random is $\frac{1}{5}$ then find the probability of drawing a yellow ball at random. **2**

SECTION C

Q. No. 26 to 31 are Short Answer Questions of 3 marks each.

26. Two alarm clocks ring their alarms at regular intervals of 20 minutes and 25 minutes respectively. If they first beep together at 12 noon, at what time will they beep again together next time? **3**

27. The greater of two supplementary angles exceeds the smaller by 18°. Find measures of these two angles. **3**

28. Find the co-ordinates of the points of trisection of the line segment joining the points (–2, 2) and (7, –4). **3**

29.

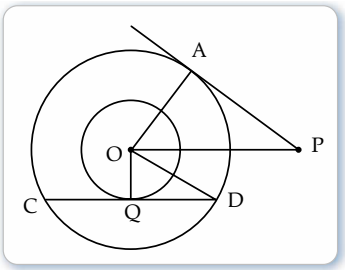

(A) In two concentric circles, the radii are OA = r cm and OQ = 6 cm, as shown in the figure. Chord CD of larger circle is a tangent to smaller circle at Q. PA is tangent to larger circle. If PA = 16 cm and OP = 20 cm, the length CD. **3**

OR

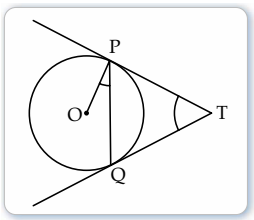

(B) In given figure, two tangents TP and TQ are drawn to a circle with centre O from an external point T. Prove that ∠PTQ = 2 ∠OPQ. **3**

30. **(A)** A solid is in the form of a cylinder with hemi-spherical ends of same radii. The total height of the solid is 20 cm and the diameter of the cylinder is 14 cm. Find the surface area of the solid. **3**

OR

(B) A juice glass is cylindrical in shape with hemi-spherical raised up portion at the bottom. The inner diameter of glass is 10 cm and its height is 14 cm. Find the capacity of the glass. (use π = 3.14) **3**

31. Prove that: $(\cot\theta - \operatorname{cosec}\theta)^2 = \dfrac{1-\cos\theta}{1+\cos\theta}$. **3**

SECTION D

Q. No. 32 to 35 are Long Answer Questions of 5 marks each.

32. **(A)** If a line is drawn parallel to one side of a triangle to intersect the other two sides in distinct points, then prove that other two sides are divided in the same ratio. **5**

OR

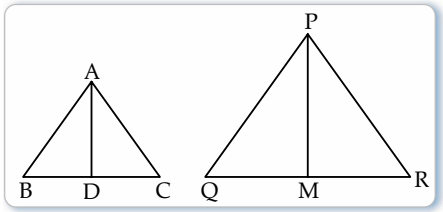

(B) Sides AB and AC and median AD of a ΔABC are respectively proportional to sides PQ and PR and median PM of ΔPQR. Show that ΔABC ~ ΔPQR. **5**

33. How many terms of the A.P. 27, 24, 21, …….. must be taken so that their sum is 105? Which term of the A.P. is zero? **5**

34. **(A)** The shadow of a tower standing on a level ground is found to be 40 m longer when the Sun's altitude is 30° than when it was 60°. Find the height of the tower and the length of original shadow. (use √3= 1.73) **5**

OR

(B) The angles of depression of the top and the bottom of an 8 m tall building from the top of a multi-storeyed building are 30° and 45° respectively. Find the height of the multi-storeyed building and the distance between the two buildings. (use √3= 1.73) **5**

35. A chord of a circle of radius 14 cm subtends an angle of 90° at the centre. Find the area of the corresponding minor and major segments of the circle. **5**

SECTION E

Q. No. 36 to 38 are Case-Based Questions of 4 marks each.

36.

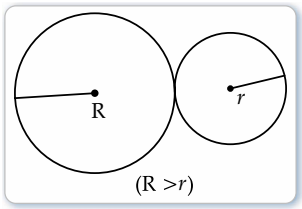

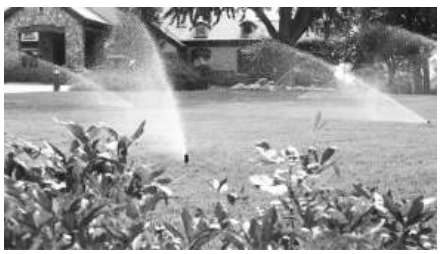

To keep the lawn green and cool, Sadhna uses water sprinklers which rotate in circular shape and cover a particular area.

The diagram below shows the circular areas covered by two sprinklers :

Two circles touch externally. The sum of their areas is 130 π sq m and the distance between their centres is 14 m.

Based on above information, answer the following questions :

(i) Obtain a quadratic equation involving R and r from above. 1

(ii) Write a quadratic equation involving only r. 1

(iii) (a) Find the radius r and the corresponding area irrigated. 2

OR

(b) Find the radius R and the corresponding area irrigated. 2

37.

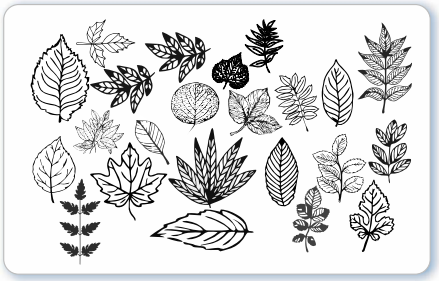

Gurpreet is very fond of doing research on plants. She collected some leaves from different plants and measured their lengths in mm.

The data obtained is represented in the following table:

Length (in mm):	70-80	80-90	90-100	100-110	110-120	120-130	130-140
Number of leaves:	3	5	9	12	5	4	2

Based on the above information, answer the following questions :

(i) Write the median class of the data. 1

(ii) How many leaves are of length equal to or more than 10 cm? 1

(iii) (a) Find median of the data. 2

OR

(b) Write the modal class and find the mode of the data. 2

38.

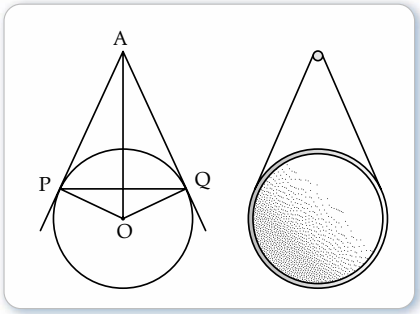

The picture given below shows a circular mirror hanging on the wall with a cord. The diagram represents the mirror as a circle with centre O. AP and AQ are tangents to the circle at P and Q respectively such that AP = 30 cm and ∠PAQ = 60°.

Based on the above information, answer the questions:

(i) Find the length PQ. 1

(ii) Find m ∠POQ. 1

(iii) (a) Find the length OA. 2

OR

(b) Find the radius of the mirror. 2

Delhi Set-2 430/1/2

Note: *Except these, all other question have been given in Delhi Set-1*

SECTION A - 20 MARKS

Q.No. 1 to 20 are multiple Choice Questions of 1 mark each.

1. LCM (850, 500) is: 1

(a) 850×50 (b) 17×500

(c) $17 \times 5^2 \times 2^2$ (d) $17 \times 5^3 \times 2$

8. Three coins are tossed together. The probability of getting exactly one tail, is: 1

(a) $\frac{1}{8}$ (b) $\frac{1}{4}$

(c) $\frac{7}{8}$ (d) $\frac{3}{8}$

10. Outer surface area of a cylindrical juice glass with radius 7 cm and height 10 cm, is: 1

(a) 440 sq cm (b) 594 sq cm

(c) 748 sq cm (d) 1540 sq cm

11. On a throw of a die, if getting 6 is considered success then probability of losing the game is: 1

(a) 0 (b) 1

(c) $\frac{1}{6}$ (d) $\frac{5}{6}$

SECTION-B

Q. No. 21 to 25 are Very Short Answer Questions of 2 marks each.

23. In a ΔABC, ∠A = 90°. If tan C = $\sqrt{3}$, then find the value of sin B + cos C– $\cos^2$ B. 2

24.

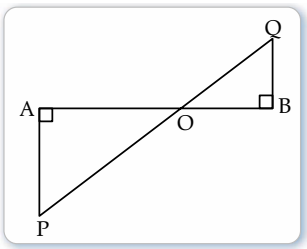

In the given figure, AP ⊥ AB and BQ ⊥ AB. If OA = 15 cm, BO=12 cm and AP = 10 cm, then find the length of BQ.

2

SECTION-C

Q. No. 26 to 31 are Short Answer Questions of 3 marks each.

26. Prove that: $\sqrt{\frac{\sec A-1}{\sec A+1}}+\sqrt{\frac{\sec A+1}{\sec A-1}}=2\operatorname{cosec}A$ 3

30.

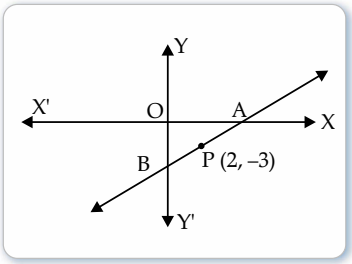

The line AB intersects x-axis at A and y-axis at B. The point P(2,3) lies on AB such that AP: PB = 3: 1. Find the co-ordinates of A and B. **3**

SECTION D

Q. No. 32 to 35 are Long Answer Questions of 5 marks each.

32.

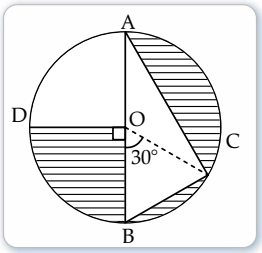

O is the centre of the circle. If AC = 28 cm, BC = 21 cm, ∠BOD = 90° and ∠BOC = 30°, then find the area of the shaded region given in the figure. **5**

35. In an A.P. if $S_n = 4n^2 - n$, then

(i) find the first term and common difference. **5**

(ii) write the A.P.

(iii) which term of the A.P. is 107?

Delhi Set-3 430/1/3

Note: *Except these, all other question have been given in Delhi Set-1 & 2.*

SECTION A - 20 MARKS

Q.No. 1 to 20 are multiple Choice Questions of 1 mark each.

4. The curved surface area of a right circular cone of radius 7 cm is 550 sq cm. The slant height of the cone is : **1**

(a) 24 cm **(b)** 25 cm

(c) 22 cm **(d)** 20 cm

9. If HCF (96, 404) = 4, then LCM (96, 404) is: **1**

(a) 9600 **(b)** 96 × 404

(c) 404 **(d)** 9696

13. Which of the following cannot be the probability of an event? **1**

(a) 52% **(b)** $\frac{1}{3}\%$

(c) 0.99 **(d)** $\frac{1}{0.99}$

15. Two dice are rolled together. The probability of getting at least one 6, is: **1**

(a) $\frac{1}{3}$ **(b)** $\frac{11}{36}$

(c) $\frac{1}{6}$ **(d)** $\frac{10}{36}$

SECTION-B

Q. No. 21 to 25 are Very Short Answer Questions of 2 marks each.

24. If $\sin A = \frac{1}{2}$ and $\cos B = \frac{1}{\sqrt{2}}$, then find the value of $\sin A \sin B + \cos A \cos B$. **2**

25.

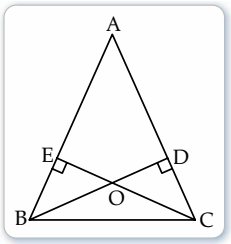

In the given figure, in ΔABC, BD and CE are perpendiculars to AC and AB respectively. Prove that: AE×BD = AD×CE. **2**

SECTION-C

Q. No. 26 to 31 are Short Answer Questions of 3 marks each.

29. Prove that: $\sin^6\theta + \cos^6\theta + 3\sin^2\theta\cos^2\theta = 1$ **3**

31. If A(2, –1), B(*a*, 4), C(–2, *b*) and D(–3, –2) are vertices of a parallelogram ABCD taken in order, then find the values of *a* and *b*. Also, find the length of the sides of the parallelogram. **3**

Q. **No. 32 to 35 are Long Answer Questions of 5 marks each.**

32.

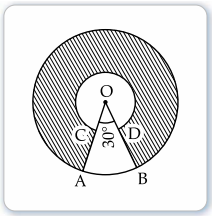

In the given figure, two concentric circles with centre O have radii 14 cm and 7 cm. If∠AOB = 30°, find the area of the shaded region. **5**

34. In an A.P. of 50 terms, the sum of first 10 terms is 250 and the sum of its last 15 terms is 2625. Find the A.P. so formed. **5**

Outside Delhi Set-1 **430/2/1**

SECTION A - 20 MARKS

(Multiple Choice Questions)

Section-A consists of 20 Multiple Choice Questions of 1 mark each.

1. The HCF of smallest 2 - digit number and the smallest composite number is: **1**

(a) 2 **(b)** 20
(c) 40 **(d)** 4

2. The value of k for which the pair of linear equations $x + y - 4 = 0$ and $2x + ky - 8 = 0$ has infinitely many solutions, is **1**

(a) $k \neq 2$ **(b)** $k \neq -2$
(c) $k = 2$ **(d)** $k = -2$

3. Which of the following equations has 2 as a root ? **1**

(a) $x^2 - 4x + 5 = 0$ **(b)** $x^2 + 3x - 12 = 0$
(c) $2x^2 - 7x + 6 = 0$ **(d)** $3x^2 - 6x - 2 = 0$

4. In an A.P., if $d = -4$ and $a_7 = 4$, then the first term 'a' is equal to **1**

(a) 6 **(b)** 7
(c) 20 **(d)** 28

5. The distance of the point (5, 4) from the origin is **1**

(a) 41 **(b)** $\sqrt{41}$
(c) 3 **(d)** 9

6. If $\sin A = \frac{3}{5}$, then value of cot A is: **1**

(a) $\frac{3}{4}$ **(b)** $\frac{4}{3}$
(c) $\frac{4}{5}$ **(d)** $\frac{5}{4}$

7. $\frac{1+\tan^2 A}{1+\cot^2 A}$ is equal to

(a) $\sec^2 A$ **(b)** -1
(c) $\cot^2 A$ **(d)** $\tan^2 A$

8. $\frac{2\tan 30°}{1-\tan^2 30°}$ is equal to **1**

(a) cos 60° **(b)** sin 60°
(c) tan 60° **(d)** sin 30°

9. A quadratic polynomial, the sum of whose zeroes is –5 and their product is 6, is **1**

(a) $x^2 + 5x + 6$ **(b)** $x^2 - 5x + 6$
(c) $x^2 - 5x - 6$ **(d)** $-x^2 + 5x + 6$

10. The zeroes of the polynomial $3x^2 + 11x - 4$ are: **1**

(a) $\frac{1}{3}, 4$ **(b)** $-\frac{1}{3}, -4$
(c) $\frac{1}{3}, -4$ **(d)** $\frac{-1}{3}, 4$

11. The annual rainfall record of a city for 66 days is given in the following table **1**

Rainfall (in cm):	0-10	10 - 20	20 - 30	30 - 40	40-50	50 - 60
Number of days :	22	10	8	15	5	6

The difference of upper limits of modal and median classes is :

(a) 10 **(b)** 15
(c) 20 **(d)** 30

12. If P(A) denotes the probability of an event A, then **1**

(a) P(A) <0 **(b)** P(A) >1
(c) $0 \le P(A) \le 1$ **(d)** $-1 \le P(A) \le 1$

13. The total surface area of a solid hemisphere of radius 7 cm is: **1**

(a) 98π cm^2 **(b)** 147π cm^2
(c) 196π cm^2 **(d)** $228\frac{2}{3}\pi$ cm^2

14. The difference of the areas of a minor sector of angle 120° and its corresponding major sector of a circle of radius 21 cm, is **1**

(a) 231 cm^2 **(b)** 462 cm^2
(c) 346.5 cm^2 **(d)** 693 cm^2

15. The graph of a pair of linear equations $a_1x + b_1y = c_1$, and $a_2x + b_2y = c_2$ in two variables x and y represents parallel lines, if **1**

(a) $\frac{a_1}{a_2} \neq \frac{b_1}{b_2}$ **(b)** $\frac{a_1}{a_2} = \frac{b_1}{b_2} = \frac{c_1}{c_2}$
(c) $\frac{a_1}{a_2} \neq \frac{b_1}{b_2} = \frac{c_1}{c_2}$ **(d)** $\frac{a_1}{a_2} = \frac{b_1}{b_2} \neq \frac{c_1}{c_2}$

16.

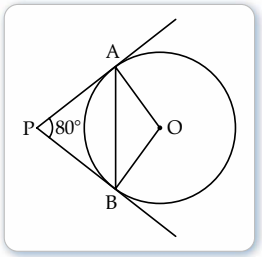

In the given figure, tangents PA and PB from a point P to a circle with centre O are inclined to each other at an angle of 80°. ∠ABO is equal to **1**

(a) 40° **(b)** 80°
(c) 100° **(d)** 50°

17. A line intersecting a circle in two distinct points is called a **1**

(a) secant **(b)** chord
(c) diameter **(d)** tangent

18. If a pole 6 m high casts a shadow $2\sqrt{3}$m long on the ground, then the sun's elevation is **1**

(a) 30° **(b)** 45°
(c) 60° **(d)** 90°

(Assertion - Reason based questions)

Directions : In question numbers 19 and 20, a statement of Assertion (A) is followed by a statement of Reason (R). Choose the correct option :

(a) Both Assertion (A) and Reason (R) are correct and Reason (R) is the correct explanation of Assertion (A).

(b) Both Assertion (A) and Reason (R) are correct but Reason (R) is not the correct explanation of Assertion (A).

(c) Assertion (A) is true, but Reason (R) is false.

(d) Assertion (A) is false, but Reason (R) is true.

19. **Assertion (A)** : A line drawn parallel to any one side of a triangle intersects the other two sides in the same ratio. **1**

Reason (R): Parallel lines cannot be drawn to any side of a triangle.

20. **Assertion (A):** The point (0, 4) lies on y -axis. **1**

Reason (R): The x-coordinate of a point, lying on y -axis, is zero.

SECTION B

(Very Short Answer Type Questions)

Q. Nos. 21 to 25 are Very Short Answer type questions of 2 marks each.

21. Find the HCF of 84 and 144 by prime factorisation method **2**

22. **(a)** The sum of two natural numbers is 70 and their difference is 10. Find the natural numbers. **2**

OR

(b) Solve for x and y: **2**

$x - 3y = 7$

$3x - 3y = 5$

23. 15 defective pens are accidentally mixed with 145 good ones. One pen is taken out at random from this lot. Determine the probability that the pen taken out is a good one. **2**

24.

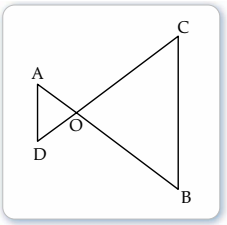

(a) In the given figure, OA·OB= OC·OD, Prove that ΔAOD ~ ΔCOB. **2**

OR

(b)

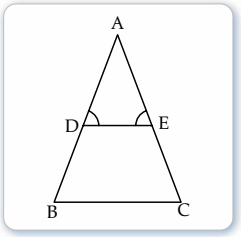

In the given figure, $\angle D = \angle E$ and $\frac{AD}{DB} = \frac{AE}{EC}$. Prove that ΔABC is isosceles.

2

25. Prove that the tangents drawn at the ends of a diameter of a circle are parallel to each other. **2**

SECTION C

(Short Answer Type Questions)

Q. Nos. 26 to 31 are Short Answer type questions of 3 marks each.

26. Two dice are tossed simultaneously. Find the probability of getting **3**

(a) an even number on both the dice.

(b) the sum of two numbers more than 9.

27. **(a)** In two concentric circles, a chord of length 24 cm of larger circle touches the smaller circle, whose radius is 5 cm. Find the radius of the larger circle. **3**

OR

(b) Prove that the angle between the two tangents drawn from an external point to a circle is supplementary to the angle subtended by the line segment joining the points of contact at the centre. **3**

28. Prove that $7 - 3\sqrt{5}$ is an irrational number, given that $\sqrt{5}$ is an irrational number. **3**

29. **(a)** Zeroes of the quadratic polynomial $x^2 - 3x + 2$ are α and β .Construct a quadratic polynomial whose zeroes are 2α+ 1 and 2β + 1. **3**

OR

(b) Find the zeroes of the polynomial $4x^2 - 4x + 1$ and verify there lationship between the zeroes and the coefficients. **3**

30. Prove that $\frac{\tan\theta}{1-\cot\theta} + \frac{\cot\theta}{1-\tan\theta} = 1 + \sec\theta \operatorname{cosec}\theta$ **3**

31. A car has two wipers which do not overlap. Each wiper has a blade of length 21 cm sweeping through an angle of 120°. Find the area cleaned at each sweep of the blades. **3**

SECTION D

(Long Answer Type Questions)

Q. Nos. 32 to 35 are Long Answer type questions of 5 marks each.

32. A cottage industry produces a certain number of toys in a day. The cost of production of each toy (in rupees) was found to be 55 minus the number of toys produced in a day. On a particular day, the total cost of production was ₹750. Find the total number of toys produced on that day. **5**

33. A TV tower stands vertically on a bank of a canal. From a point on the other bank exactly opposite the tower, the angle of elevation of the top of the tower is 60°. From another point 20 m away from this point on the line joining this point to the foot of the tower, the angle of elevation of the top of the tower is 30°. **5**

Find the height of the tower and the width of the canal.[Use $\sqrt{3} = 1.732$]

34.

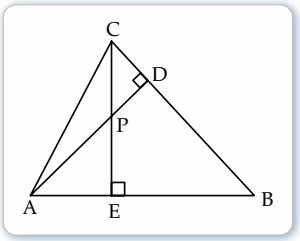

(a) In the given figure, altitudes CE and AD of ΔABC intersect each other at the point P. **1+2+2**

Show that

(i) Δ AEP ~ Δ CDP

(ii) Δ ABD ~ Δ CBE

(iii) Δ AEP ~ Δ ADB

OR

(b) AD and PM are medians of triangles ABC and PQR, respectively,where Δ ABC ~ Δ PQR. Prove that $\frac{AB}{PQ} = \frac{AD}{PM}$. **5**

35. **(a)**

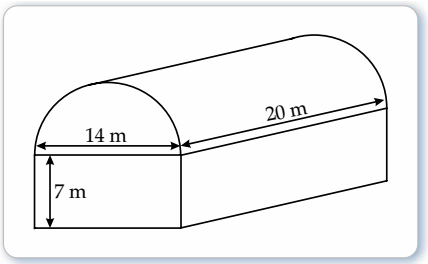

A textile industry runs in a shed. This shed is in the shape of a cuboid surmounted by a half cylinder. If the base of the industry is of dimensions 14 m × 20 m and the height of the cuboidal portion is 7 m, find the volume of air that the industry can hold. Further, suppose the machinery in the industry occupies a total space of 400 m^3. Then, how much space is left in the industry ? **5**

OR

(b) From a solid cylinder of height 8 cm and radius 6 cm, a conical cavity of the same height and same radius is carved out. Find the total surface area of the remaining solid. (Take $\pi = 3.14$) **5**

SECTION E

(Case Study based Questions)

Q. Nos. 36 to 38 are Case Study based Questions of 4 marks each.

36.

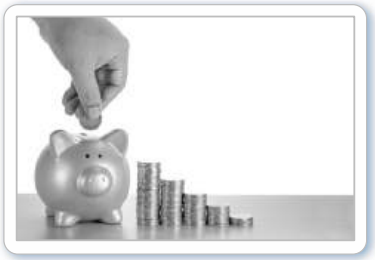

Saving money is a good habit and it should be inculcated in children right from the beginning. Rehan's mother brought a piggy bank for Rehan and puts one ₹5 coin of her savings in the piggy bank on the first day. She increases his savings by one ₹5 coin daily.

Based on the above information, answer the following questions :

(i) How many coins were added to the piggy bank on 8th day ? **1**

(ii) How much money will be there in the piggy bank after 8 days ? **1**

(iii) **(a)** If the piggy bank can hold one hundred twenty ₹5 coins in all,find the number of days she can contribute to put ₹5 coins into it . **2**

OR

(ii) **(b)** Find the total money saved, when the piggy bank is full. **2**

37.

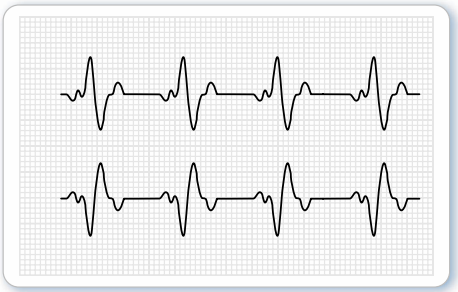

Heart Rate : The heart rate is one of the 'vital signs' of health in the human body. It measures the number of times per minute that the heart contracts or beats. While a normal heart rate does not guarantee that a person is free of health problems, it is a useful benchmark for identifying a range of health issues.

Thirty women were examined by doctors of AIIMS and the number of heart beats per minute were recorded and summarized as follows :

Number of heart beats per minute	Number of Women
65 - 68	2
68-71	4
71-74	3
74 - 77	8
77- 80	7
80- 83	4
83-86	2

Based on the above information, answer the following questions :

(i) How many women are having heart beat in the range 68 –77 ? **1**

(ii) What is the median class of heart beats per minute for thesewomen ? **1**

(iii) (a) Find the modal value of heart beats per minute for these women. **2**

OR

(iii) (b) Find the median value of heart beats per minute for these women. **2**

38.

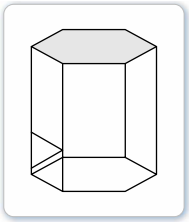

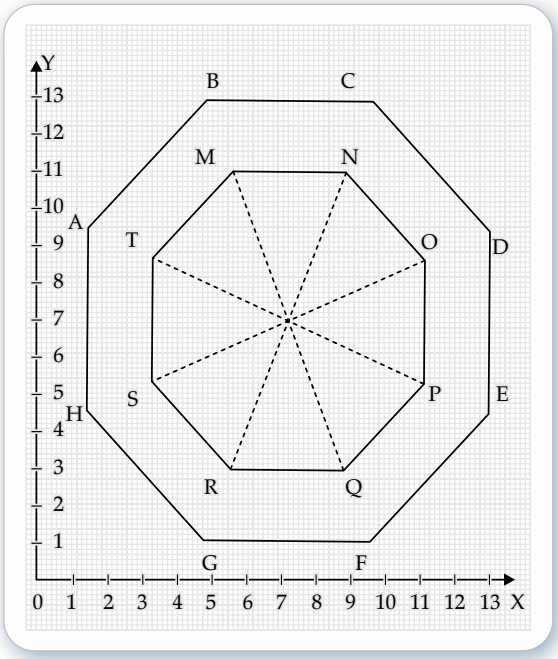

The top of a table is hexagonal in shape.

On the basis of the information given above, answer the following questions:

(i) Write the coordinates of A and B. **1**

(ii) Write the coordinates of the mid-point of line segment joining C and D. **1**

(iii) (a) Find the distance between M and Q. **2**

OR

(iii) (b) Find the coordinates of the point which divides the line segment joining M and N in the ratio 1:3 internally. **2**

Outside Delhi Set-2 430/2/2

Note: *Except these, all other question have been given in Outside Delhi Set-1*

SECTION A

(Multiple Choice Questions)

Section-A consists of 20 Multiple Choice Questions of 1 mark each.

5. If $\sin^2\theta = \frac{3}{4}$, then θ is **1**

(a) 30° **(b)** 45°

(c) 60° **(d)** 90°

6. The zeroes of the polynomial $3x^2 - 5x - 2$, are: **1**

(a) $\frac{1}{3}, 2$ **(b)** $\frac{-1}{3}, 2$

(c) $\frac{-1}{3}, -2$ **(d)** $\frac{1}{3}, -2$

7. A pole $7\sqrt{3}$ m high casts a shadow 21 m long on the ground, then the sun's elevation is: **1**

(a) 30° **(b)** 45°

(c) 60° **(d)** 90°

16. Which of the following quadratic equations has –1 as a root? **1**

(a) $x^2 - 4x - 5 = 0$ **(b)** $-x^2 - 4x + 5 = 0$

(c) $x^2 + 3x + 4 = 0$ **(d)** $x^2 - 5x + 6 = 0$

17. The distance of the point (3, 4) from the origin is **1**

(a) 25 **(b)** 5

(c) 7 **(d)** 1

18. If the first term of an AP is –3 and common difference –2, then the seventh term is **1**

(a) –9 **(b)** 9

(c) –17 **(d)** –15

SECTION B

(Very Short Answer Type Questions)

Q. Nos. 21 to 25 are Very Short Answer type questions of 2 marks each.

22. A lot consists of 165 ball pens of which 30 are defective and the others are good. Rakshita will buy a pen if it is good. The shopkeeper draws one pen at random and gives it to Rakshita. What is the probability that she will buy it? **2**

SECTION C

(Short Answer Type Questions)

Q. Nos. 26 to 31 are Short Answer type questions of 3 marks each.

26. To warn ships for underwater rocks, a light house spreads a red coloured light over a sector of angle 80° to a distance of 16.5 km. Find the area of the sea over which the ships are warned. (Use $\pi = 3.14$) **3**

27. **(a)** Zeroes of the quadratic polynomial $x^2 + x - 6$ are 'α' and 'β'. Construct a quadratic polynomial whose zeroes are $\frac{1}{\alpha}$ and $\frac{1}{\beta}$. **3**

OR

(b) Find the zeros of the polynomial $2x^2 + 3x - 2$ and verify the relationship between the zeroes and the coefficients.

SECTION D

(Long Answer Type Questions)

Q. Nos. 32 to 35 are Long Answer type questions of 5 marks each.

34. From the top of a 7 m high building, the angle of elevation of the top of a cable tower is 60° and the angle of depression of its foot is 45°. Determine the height of the tower. (Use $\sqrt{3} = 1.732$) **5**

35. A cottage industry produces a certain number of pottery articles in a day. It was observed that on a particular day that the cost of production of each article (in rupees) was 3 more than twice the number of articles produced on that day. If the total cost of production on that day was ₹ 90, find the number of articles produced and the cost of each article. **5**

Outside Delhi Set-3 430/2/3

Note: *Except these, all other question have been given in Outside Delhi Set-1 & 2*

SECTION A

(Multiple Choice Questions)

Section-A consists of 20 Multiple Choice Questions of 1 mark each.

1. The total surface area of a cube of side 20 cm is **1**

(a) $240 cm^2$ **(b)** $160 cm^2$

(c) $2400 cm^2$ **(d)** $1600 cm^2$

9. If n is any natural number, then which of the following numbers ends with digit 0? **1**

(a) $(3 \times 2)^n$ **(b)** $(5 \times 2)^n$

(c) $(6 \times 2)^n$ **(d)** $(4 \times 2)^n$

10. If $5 \cos A - 4 = 0$ then the value of tan A is **1**

(a) $\frac{3}{4}$ **(b)** $\frac{4}{3}$

(c) $\frac{3}{5}$ **(d)** $\frac{4}{5}$

14. The value of 'p' for which the pair of equations $-2x + 3y - 9 = 0$ and $4x + py + 7 = 0$ has a unique solution is **1**

(a) $p \neq 6$ **(b)** $p = 6$

(c) $p = -6$ **(d)** $p \neq -6$

15. $\frac{\text{cosec}^2 A - \cot^2 A}{1 - \sin^2 A}$ is equal to **1**

(a) $\sin^2 A$ **(b)** $\cos^2 A$

(c) $\sec^2 A$ **(d)** $\tan^2 A$

SECTION B

(Very Short Answer Type Questions)

Q. Nos. 21 to 25 are Very Short Answer type questions of 2 marks each.

23. Find the LCM of 231 and 396 by prime factorisation method. **2**

SECTION C

(Short Answer Type Questions)

Q. Nos. 26 to 31 are Short Answer type questions of 3 marks each.

28. All the kings and queens are removed from a deck of 52 playing cards. Remaining cards are well shuffled and then a card is drawn at random. Find the probability that the drawn card is **1+1+1**

(a) an ace of hearts

(b) a black card

(c) a jack of spades

31. Prove that $5\sqrt{2} - 3$ is an irrational number, given that $\sqrt{2}$ is an irrational number. **3**

SECTION E

(Long Answer Type Questions)

Q. Nos. 32 to 35 are Long Answer type questions of 5 marks each.

35. The area of a rectangular plot is 528 m². The length of the plot (in metres) is one more than twice the breadth. Find the length and breadth of the plot. Also, find the cost of levelling the plot at the rate of ₹80 per square metre.

ANSWERS

Delhi Set–1 430/1/1

SECTION–A

1. Option (b) is correct.

Explanation:

Given that,

Polynomial as $kx^2 - 4x - 7$

Product of zeroes = 2

We know that,

For $ax^2 + bx + c$,

Product of zeroes $= \frac{c}{a}$

So, we have,

$\Rightarrow \quad 2 = \frac{-7}{k}$

$\Rightarrow \quad k = \frac{-7}{2}$

2. Option (d) is correct.

Explanation:

Given that,

$\Rightarrow a = 8, a_{10} = -19$

We know that,

$\Rightarrow \quad a_{10} = a + 9d = -19$

$\Rightarrow \quad 8 + 9d = -19$

$\Rightarrow \quad 9d = -19 - 8$

$\Rightarrow \quad 9d = -27$

$\Rightarrow \quad d = \frac{-27}{9}$

$\Rightarrow \quad d = -3$

3. Option (d) is correct.

Explanation:

The points are, (–1, 3) and $(8, \frac{3}{2})$

Using midpoint formula,

$$(x, y) = \left(\frac{-1+8}{2}, \frac{3+\frac{3}{2}}{2}\right)$$

$$(x, y) = \left(\frac{7}{2}, \frac{9}{4}\right)$$

So, $\left(\frac{7}{2}, \frac{9}{4}\right)$ is the required midpoint.

4. Option (b) is correct.

Explanation:

Given that,

$\Rightarrow \quad \sin\theta = \frac{1}{3}$

We have,

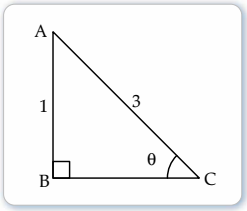

In right ΔABC,

$$BC = \sqrt{9-1} = \sqrt{8} = 2\sqrt{2}$$

$\Rightarrow \sec\theta = \frac{AC}{BC} = \frac{3}{2\sqrt{2}}$

5. Option (a) is correct.

Explanation:

HCF of 132 and 77

$132 = 2 \times 2 \times 3 \times 11$

$77 = 7 \times 11$

HCF (132, 77) = 11

6. Option (b) is correct.

Explanation:

Given that,

Roots of quadratic equation $4x^2 - 5x + k = 0$ are real and equal

On comparing with $ax^2 + bx + c = 0$

We get, $a = 4$, $b = -5$ and $c = k$

For real and equal roots,

$\Rightarrow \quad b^2 - 4ac = 0$

$\Rightarrow \quad (-5)^2 - 4(4)(k) = 0$

$\Rightarrow \quad 16k = 25$

$\Rightarrow \quad k = \frac{25}{16}$

7. Option (d) is correct.

Explanation:

Given that,

P(winning) = p

So, P(loosing) = P(not winning) = $1 - p$

8. Option (a) is correct.

Explanation:

Given the points are (2, –3) and (–2, 3)

Using the distance formula,

$\rightarrow \sqrt{(2-(-2))^2 + (-3-3)^2}$

$\rightarrow \sqrt{16+36}$

$\rightarrow \sqrt{52} = 2\sqrt{13}$

So, the distance between the points is $2\sqrt{13}$ units.

9. Option (c) is correct.

Explanation:

Given that,

$\Rightarrow \quad \sin^2\theta + \sin\theta + \cos^2\theta = 2$

$\Rightarrow (\sin^2\theta + \cos^2\theta) + \sin\theta = 2$

$\Rightarrow \quad 1 + \sin\theta = 2$

(As $\sin^2\theta + \cos^2\theta = 1$)

$\Rightarrow \quad \sin\theta = 1 = \sin 90^\circ$

$\Rightarrow \quad \theta = 90^\circ$

10. Option (d) is correct.

Explanation:

We know that,

In a well shuffled deck of cards,

Total outcomes = 52

Favourable outcomes of getting red queen = 2

So, P(red queen) = $\frac{2}{52} = \frac{1}{26}$

11. Option (b) is correct.

Explanation:

Median is the statistical measure that divides a statistical data arranged in order into two equal parts.

12. Option (c) is correct.

Explanation:

Given that,

Radius of sphere, $r = \frac{7}{2}$ cm

We know that,

Volume of Sphere $= \frac{4}{3}\pi r^3$

$$\text{Volume} = \frac{4}{3} \times \frac{22}{7} \times \frac{7}{2} \times \frac{7}{2} \times \frac{7}{2}$$

$$\text{Volume} = \frac{11 \times 7 \times 7}{3} = \frac{539}{3}\text{cm}^3$$

13. Option (a) is correct.

Explanation:

Given that,

Mean = 21

Median = 23

Using empirical relation,

Mode = 3Median – 2Mean

Mode = 3 × 23 – 2 × 21

Mode = 69 – 42 = 27

14. Option (d) is correct.

Explanation:

Given that,

Height of cone, h = 24 cm

Radius of cone, r = 7 cm

Slant height of cone,

$l = \sqrt{24^2 + 7^2}$

$l = \sqrt{625} = 25\text{cm}$

15. Option (b) is correct.

Explanation:

Given that,

One zero of polynomial = –3

$P(x) = (\alpha - 1)x^2 + \alpha x + 1$

Also, P(–3) = 0

$\Rightarrow \quad (\alpha - 1)(3)^2 + 3\alpha + 1 = 0$

$\Rightarrow \quad 9\alpha - 9 + 3\alpha + 1 = 0$

$\Rightarrow \quad 12\alpha = 8$

$\Rightarrow \quad \alpha = \frac{8}{12} = \frac{2}{3}$

16. Option (c) is correct.

Explanation:

Given that,

Length of diameter of circle = 6 cm

One end of diameter = (–4, 0)

Other end of diameter on x-axis will be of the form $(x, 0)$

Using distance formula,

$\rightarrow \sqrt{(x-(-4))^2 + (0-0)^2} = 6$

$\rightarrow x + 4 = 6$

$\rightarrow x = 2$

So, the other end of diameter is (2, 0).

17. Option (b) is correct.

Explanation:

Given that,

Pair of linear equations as $5x + 2y - 7 = 0$ and $2x + ky + 1 = 0$

For no solution,

$\rightarrow \frac{5}{2} = \frac{2}{k} \neq \frac{-7}{1}$

$\rightarrow \frac{5}{2} = \frac{2}{k}$

$\rightarrow k = \frac{4}{5}$

18. Option (c) is correct.

Explanation:

We know that,

On rolling two dice,

Total number of possible outcomes = 36

Favourable outcomes are {(1, 1), (2,2), (3, 3), (4, 4), (5, 5), (6, 6)} = 6

So, P(doublet) = $\frac{6}{36} = \frac{1}{6}$

19. Option (c) is correct.

Explanation:

In the given figure OAPB is a cyclic quadrilateral with PA and PB as tangents drawn from an external point P.

Also, $\angle AOB + \angle APB = 180^\circ$

As the sum of opposite angles of a cyclic quadrilateral is 180°

So, Assertion is true but reason is false.

20. Option (a) is correct.

Explanation:

For the polynomial,

$\Rightarrow \quad p(x) = x^2 - 2x - 3$

$\Rightarrow \quad p(x) = x^2 - 3x + x - 3$

$\Rightarrow \quad p(x) = x(x - 3) + 1(x - 3)$

$\Rightarrow \quad p(x) = (x - 3)(x + 1)$

So, the zeroes are 3 and –1

Also, the graph of given polynomial intersects x-axis at points (3, 0) and (–1, 0)

So, both assertion and reason are true and reason explains assertion completely.

SECTION–B

21.

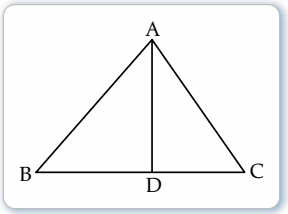

Given that,
$\angle ADC = \angle BAC$

In ΔADC and ΔBAC, we have
$\angle ADC = \angle BAC$ (given)
$\angle C = \angle C$ (common)
By AA similarity criterion
$\Delta ADC \sim \Delta BAC$
So, $\frac{AC}{BC} = \frac{DC}{AC}$
$\Rightarrow AC^2 = BC \times DC$

22. (A)
Given the pair of linear equations as,
$\Rightarrow x + 2y = 9$ ----(i)
$\Rightarrow -2x + y = 2$ ----(ii)
Multiplying eqn(i) by 2 and adding to eqn (ii), we get
$\Rightarrow (-2x + y) + (2x + 4y) = 2 + 18$
$\Rightarrow 5y = 20$
$\Rightarrow y = 4$
Putting in eqn(i),
$\Rightarrow x + 2(4) = 9$
$\Rightarrow x = 9 - 8 = 1$
So, the required solution is $x = 1$ and $y = 4$

OR

(B)
Given the equations of line are
$\Rightarrow x + y = -1$ ---(i)
$\Rightarrow x - y = 1$ ---(ii)
The intersection point of both the lines will be the point that lies on both the lines,
So, adding eqn (i) and (ii),
$\Rightarrow (x + y) + (x - y) = -1 + 1$
$\Rightarrow 2x = 0$
$\Rightarrow x = 0$
Putting in eqn (i),
$\Rightarrow 0 + y = -1$
$\Rightarrow y = -1$
So, the point will be $(x, y) = (0, -1)$
Hence, the point $(-4, 3)$ does not lie on both the lines.

23.
(A)
Let us assume that $6 - 4\sqrt{5}$ be a rational number
Let $6 - 4\sqrt{5} = \frac{a}{b}$ [$b \neq 0$; a and b are integers]
$\Rightarrow \sqrt{5} = \frac{\left(6 - \frac{a}{b}\right)}{4}$
We know that,
$\left(6 - \frac{a}{b}\right)/4$ is a rational number.
But this contradicts the fact that $\sqrt{5}$ is an irrational number.
So, our assumption is wrong.
Therefore, $6 - 4\sqrt{5}$ is an irrational number

OR

(B)
We have
$11 \times 19 \times 23 + 3 \times 11$
$\Rightarrow 11(19 \times 23 + 3)$
$\Rightarrow 11(437 + 3)$
$\Rightarrow 11(440)$
$\Rightarrow 11(2 \times 2 \times 2 \times 5 \times 11)$
$\Rightarrow 2 \times 2 \times 2 \times 5 \times 11 \times 11$
As it can be represented as a product of more than two primes (1 and number itself).
So, it is not a prime number.

24. Given that,
$A = 30^o$ and $B = 45^o$
$\Rightarrow \sin A \cos B + \cos A \sin B$
We have,
$\Rightarrow \sin 30^o \times \cos 45^o + \cos 30^o \times \sin 45^o$
On putting the values, we get,
$\Rightarrow \frac{1}{2} \times \frac{1}{\sqrt{2}} + \frac{\sqrt{3}}{2} \times \frac{1}{\sqrt{2}}$
$\Rightarrow \frac{1}{2\sqrt{2}} + \frac{\sqrt{3}}{2\sqrt{2}}$
$\Rightarrow \frac{\left(1 + \sqrt{3}\right)}{2\sqrt{2}}$
Or
$\Rightarrow \frac{\left(\sqrt{2} + \sqrt{6}\right)}{4}$

25. Given that,
Bag contains
Number of red balls = 4
Number of white balls = 5
Let the number of yellow balls be y
Also, P(red ball) = $\frac{1}{5}$
Total number of balls = $4 + 5 + y = (9 + y)$
So, P(red) = $\frac{4}{(9 + y)} = \frac{1}{5}$
$\Rightarrow \frac{1}{5} = \frac{4}{(9 + y)}$
$\Rightarrow 9 + y = 20$
$\Rightarrow y = 11$
So, the number of yellow balls is 11.

SECTION–C

26. Given that,
Two alarms ring at regular intervals of 20 and 25 minutes, respectively.

The time they will beep together again is their LCM
So, LCM(20, 25)
$20 = 2 \times 2 \times 5$
$25 = 5 \times 5$
LCM(20, 25) $= 2 \times 2 \times 5 \times 5 = 100$
So, they will beep together after 100 minutes or 1 h 40 minutes
They will beep again after 12 noon at 1:40 pm.

27. Let the smaller angle be x
Greater angle $= x + 18$
As the angles are supplementary,
So, Sum of angles $= 180^o$
$\Rightarrow \quad x + (x + 18)^o = 180^o$
$\Rightarrow \quad 2x + 18^o = 180^o$
$\Rightarrow \quad 2x = 162^o$
$\Rightarrow \quad x = 81^o$
Greater angle $= (x + 18)^o = (81 + 18)^o = 99^o$
So, the measures of angles are 81° and 99°.

28. Given the points are (–2, 2) and (7, –4)

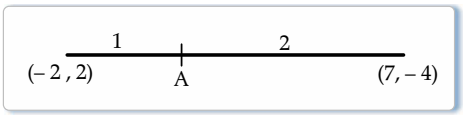

Let the points of trisection be A and B
Using the section formula we have,

Coordinates of A are as:

$$\left[\left(\frac{1(7)+2(-2)}{1+2}\right),\left(\frac{1(-4)+2(2)}{1+2}\right)\right]$$

$$=\left[\left(\frac{3}{3}\right),\left(\frac{0}{3}\right)\right]$$

$$=(1,0)$$

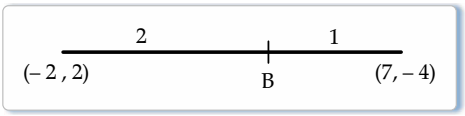

Now, the coordinates of B are as:

$$\left[\left(\frac{2(7)+1(-2)}{2+1}\right),\left(\frac{2(-4)+1(2)}{2+1}\right)\right]$$

$$=\left[\left(\frac{12}{3}\right),\left(\frac{-6}{3}\right)\right]$$

$$=(4,-2)$$

Hence, the coordinates of points of trisection are (1, 0) and (4, –2).

29. (A)

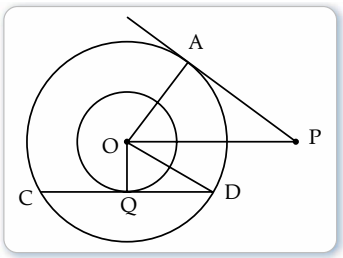

Given that,
OA = r cm, OQ = 6 cm,
PA = 16 cm, OP = 20 cm

In ΔAOP,
We have, $\angle OAP = 90^o$
(Radius is perpendicular to tangent at point of contact)
So, $OP^2 = OA^2 + AP^2$
$\Rightarrow \quad (20)^2 = r^2 + (16)^2$
$\Rightarrow \quad r^2 = 400 - 256 = 144$
$\Rightarrow \quad r = 12$ cm
Also, OA = OD = 12 cm (Radius of circle)
In ΔQOD,
We have, $\angle OQD = 90^o$ (Radius is perpendicular to tangent at point of contact)
So, $OD^2 = OQ^2 + QD^2$
$\Rightarrow \quad (12)^2 = (6)^2 + (QD)^2$
$\Rightarrow \quad QD^2 = 144 - 36 = 108$
$\Rightarrow \quad QD = 6\sqrt{3}$ cm
Also, CD = 2QD (As chord is bisected at the point of contact of circle)
So, CD $= 2 \times 6\sqrt{3} = 12\sqrt{3}$ cm
Hence, the length of CD is $12\sqrt{3}$ cm.

OR

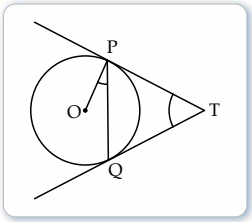

(B)
Given that,
TP and TQ are tangents to circle

To prove: $\angle PTQ = 2\angle OPQ$
We have,
TP = TQ (Lengths of tangents from an external point to a circle are equal)
$\angle TQP = \angle TPQ$ ---- (i)
(angles of equal sides are equal)
Also $\angle OPT = 90^o$ (Radius is perpendicular to tangent at point of contact)
$\Rightarrow \angle OPQ + \angle QPT = 90^o$
$\Rightarrow \quad \angle TPQ = 90^o - \angle OPQ$ -----(ii)
In ΔPTQ, we have,
$\angle PTQ + \angle TQP + \angle TPQ = 180^o$
(Sum of angles of triangle)
From (i) and (ii),
$\Rightarrow \quad \angle PTQ + \angle TPQ + \angle TPQ = 180^o$
$\Rightarrow \quad \angle PTQ + 2(90^o - \angle OPQ) = 180^o$
$\Rightarrow \quad \angle PTQ + 180^o - 2\angle OPQ = 180^o$
$\Rightarrow \quad \angle PTQ = 2\angle OPQ$
Hence, proved.

30. (A)

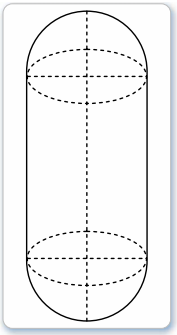

Given that,
Height of solid = 20 cm
Diameter of cylinder = 14 cm

We have,
Height of cylinder, $h = 20 - 7 - 7 = 6$ cm
Radius of cylindrical and hemispherical part,
$r = 7$ cm
Surface area of solid = Surface area of cylinder + 2 × Surface area of hemisphere
$= 2\pi rh + 2 \times 2\pi r^2$
$= 2\pi rh + 4\pi r^2$
$= 2\pi r(h + 2r)$
$= 2 \times \frac{22}{7} \times 7 \times (6 + 14)$
$= 2 \times 22 \times 20$
$= 880 \text{ cm}^2$
Hence, the surface area of solid is 880cm^2.

OR

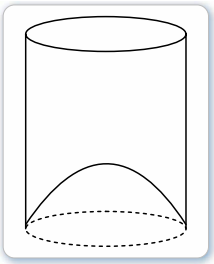

(B) Given that,
Diameter of glass = 10 cm
Height of glass = 14 cm

Capacity of glass = Volume of cylinder – Volume of hemisphere
We have,
Radius of cylinder or hemispherical part, $r = 5$ cm
Height of cylinder, $h = 14$ cm
So,
Capacity of glass $= \pi r^2 h - \left(\frac{2}{3}\right) \times \pi r^3$
$= \pi r^2\left(h - \frac{2r}{3}\right)$
$= 3.14 \times (5)^2 \times (14 - \frac{10}{3})$
$= 3.14 \times 25 \times \frac{32}{3}$
$= 837.33 \text{ cm}^3$
So, the capacity of glass is 837.33 cm^3.

31. Taking LHS,
$(\cot\theta - \operatorname{cosec}\theta)^2$
$\Rightarrow \cot^2\theta + \operatorname{cosec}^2\theta - 2 \times \cot\theta \times \operatorname{cosec}\theta$
$\Rightarrow \frac{\cos^2\theta}{\sin^2\theta} + \frac{1}{\sin^2\theta} - 2 \times \frac{\cos\theta}{\sin\theta} \times \frac{1}{\sin\theta}$
$\Rightarrow \frac{(1+\cos^2\theta)}{\sin^2\theta} - \frac{2\cos\theta}{\sin^2\theta}$
$\Rightarrow \frac{(1+\cos^2\theta - 2\cos\theta)}{\sin^2\theta}$
$\Rightarrow \frac{(1-\cos\theta)^2}{\sin^2\theta}$ (As $\sin^2\theta = 1 - \cos^2\theta$)
$\Rightarrow \frac{(1-\cos\theta)^2}{(1-\cos^2\theta)}$
$\Rightarrow \frac{(1-\cos\theta)^2}{[(1-\cos\theta)(1+\cos\theta)]}$
$\Rightarrow \frac{(1-\cos\theta)}{(1+\cos\theta)}$
LHS = RHS **Hence, proved.**

SECTION–D

32. (A)

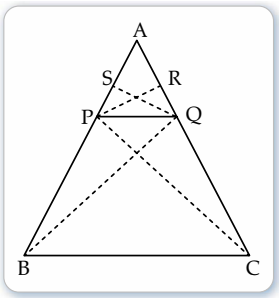

Given: ΔABC, where PQ || BC
To prove: $\frac{AP}{BP} = \frac{AQ}{CQ}$
Construction: Join BQ, PC
Draw PR ⊥ AQ and AC
QS⊥AP and AB
Proof: ΔPQB, and ΔPQC are on the same base PQ and lie between same parallel PQ and BC.
So, ar(PQB) = ar(PCQ) ...(i)

$$\frac{ar(APQ)}{ar(PBQ)} = \frac{\frac{1}{2} \times AP \times SQ}{\frac{1}{2} \times PB \times SQ}$$

$$\frac{ar(APQ)}{ar(PBQ)} = \frac{AP}{PB} \quad ...(ii)$$

$$\frac{ar(APQ)}{ar(PCQ)} = \frac{\frac{1}{2} \times AQ \times PR}{\frac{1}{2} \times QC \times PR}$$

$$\frac{ar(APQ)}{ar(PCQ)} = \frac{AQ}{QC} \quad ...(iii)$$

From, (i), (ii) and (iii),

$$\Rightarrow \frac{AP}{BP} = \frac{AQ}{QC}$$

Hence proved.

OR

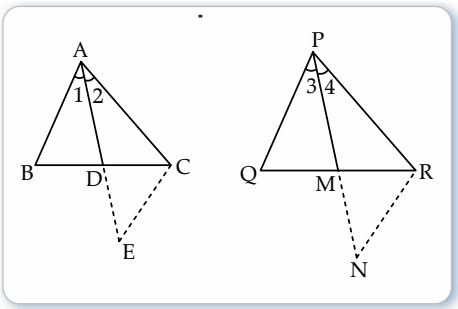

(B)

Given that, AD and PM are medians of ΔABC and ΔPQR respectively.

Also,

$$\frac{AB}{PQ} = \frac{AC}{PR} = \frac{AD}{PM}$$

To prove: ΔABC ~ ΔPQR

Construction: Produce AD to E so that AD = DE and Join CE

Similarly produce PM to N such that PM = MN, also Join RN.

Now, we have,

In ΔABD and ΔCDE,

AD = DE [By Construction]

BD = DC [∵ AD is the median]

And, ∠ADB = ∠CDE [Vertically opposite angles]

So, ΔABD ≅ ΔCED (By SAS Congruence criterion)

Also, AB = CE (By CPCT) ...(i)

In ΔPQM and ΔMNR,

PM = MN [By Construction]

QM = MR [∵ AD is the median]

And, ∠PMQ = ∠NMR [Vertically opposite angles]

So, ΔPQM ≅ ΔMNR (By SAS Congruence criterion)

Also, PQ = RN (By CPCT) ...(ii)

Now,

$$\frac{AB}{PQ} = \frac{AC}{PR} = \frac{AD}{PM}$$

From (i) and (ii),

$$\frac{CE}{RN} = \frac{AC}{PR} = \frac{AD}{PM}$$

$$\frac{CE}{RN} = \frac{AC}{PR} = \frac{2AD}{2PM}$$

$$\frac{CE}{RN} = \frac{AC}{PR} = \frac{AE}{PN}$$

So, ΔACE ~ΔPRN [By SSS similarity criterion]

Therefore, ∠2 = ∠4

Similarly, ∠1 = ∠3

Adding them,

∠1 + ∠2 = ∠3 + ∠4

⇒ ∠A = ∠P ...(iii)

Now, In ΔABC and ΔPQR we have,

$$\frac{AB}{PQ} = \frac{AC}{PR}$$ (given)

⇒ ∠A = ∠P (from (iii))

So, ΔABC ~ ΔPQR [By SAS Similarity criteria]

Hence proved.

33. Given that,

AP 27, 24, 21, ...

For the given AP,

First term, $a = 27$

Common difference, $d = 24 - 27 = -3$

Sum, S = 105 (given)

Let n number of terms be taken for sum to be 105

So, we have,

$$105 = \frac{n}{2}\left[2 \times 27 + (n-1)(-3)\right]$$

$$210 = n\left[54 - 3n + 3\right]$$

$$210 = n(57 - 3n)$$

$$210 = 57n - 3n^2$$

$$3n^2 - 57n + 210 = 0$$

$$n^2 - 19n + 70 = 0$$

$$\Rightarrow n^2 - 14n - 5n + 70 = 0$$

$$\Rightarrow n(n-14) - 5(n-14) = 0$$

$$\Rightarrow (n-14)(n-5) = 0$$

$$\Rightarrow n = 5, 14$$

So, 5 and 14 terms of the given AP must be taken to get sum as 105.

Now,

Let p^{th} term of the AP be zero

$$\Rightarrow a_p = 0$$

$$\Rightarrow a + (p-1)d = 0$$

$$\Rightarrow 27 + (p-1)(-3) = 0$$

$$\Rightarrow 27 - 3p + 3 = 0$$

$$\Rightarrow 30 = 3p$$

$$\Rightarrow p = 10$$

Hence, 10th term of the given AP is zero.

34. (A)

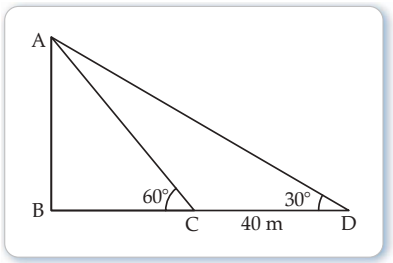

Let AB be the tower

From the given conditions,

CD = 40 m (given)

Let BC = x m

And Height of tower AB be h m

Now,

In ΔABC,

$$\Rightarrow \tan 60^\circ = \frac{AB}{BC}$$

$$\Rightarrow \tan 60^\circ = \frac{h}{x}$$

$$\Rightarrow \sqrt{3} = \frac{h}{x}$$

$$\Rightarrow h = \sqrt{3}x$$ ---(i)

In ΔABD,

$\Rightarrow \quad \tan 30^o = \frac{AB}{BD}$

$\Rightarrow \quad \frac{1}{\sqrt{3}} = \frac{h}{(x+40)}$

$\Rightarrow \quad x + 40 = \sqrt{3}h$

$\Rightarrow \quad x + 40 = \sqrt{3}(\sqrt{3}x)$ (From (i))

$\Rightarrow \quad x + 40 = 3x$

$\Rightarrow \quad 2x = 40$

$\Rightarrow \quad x = 20$ m

So, $h = 20\sqrt{3}$ m

Hence,

Height of tower = $20\sqrt{3}$ m

Length of original shadow = 20 m

OR

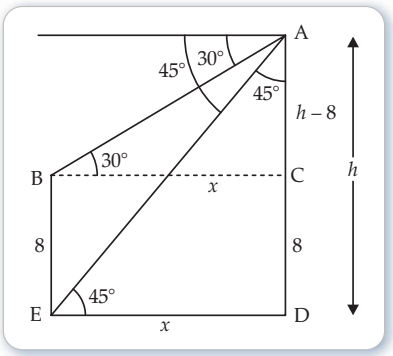

(B)

Let AD be the multi-storied building of height h m. And angle of depression of the top and bottom are 30° and 45°.

We assume that BE = 8, CD = 8 and BC = x, ED = x and AC = $h - 8$.

In ΔAED,

$\Rightarrow \quad \tan 45^o = \frac{AD}{DE}$

$\Rightarrow \quad 1 = \frac{h}{x}$

$\Rightarrow \quad h = x$

Also, In ΔABC,

$\Rightarrow \quad \tan 30^o = \frac{AC}{BC}$

$\Rightarrow \quad \frac{1}{\sqrt{3}} = \frac{(h-8)}{x}$

$\Rightarrow \quad x = h\sqrt{3} - 8\sqrt{3}$

$\Rightarrow \quad h = h\sqrt{3} - 8\sqrt{3}$ (As $h = x$)

$\Rightarrow \quad h = \frac{8\sqrt{3}}{\sqrt{3}-1}$

On simplifying,

$\Rightarrow \quad h = 4(3 + \sqrt{3})$ m

And $x = 4(3 + \sqrt{3})$ m

So, the height of multi-storied building is $4(3 + \sqrt{3})$ m and the distance between two buildings is $4(3 + \sqrt{3})$m

35.

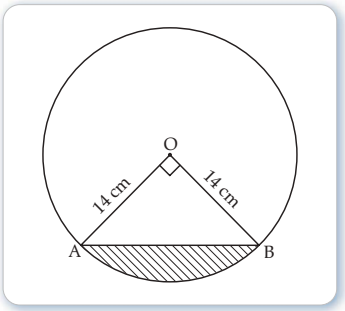

Given that,

Radius of circle, r = 14 cm

Angle subtended by chord, θ = 90°

We have,

Area of minor sector $= \frac{\pi r^2}{360^o}$

$= \frac{22}{7} \times 14 \times 14 \times \frac{90^o}{360^o}$

$= 154$ cm^2

Area of ΔAOB $= \frac{1}{2} \times 14 \times 14 = 98$ cm^2

Now,

Area of minor segment = Area of minor sector – Area of ΔAOB

Area of minor segment = 154 – 98 = 56 cm^2

Also,

Area of major segment = Area of circle – Area of minor sector

Area of major segment = $\pi r^2 - 56$

$= \frac{22}{7} \times 14 \times 14 - 56$

$= 616 - 56$

$= 560$ cm^2

So, the area of major segment = 560 cm^2

SECTION–E

36. (i)

We have,

$R + r = 14$ (given)

Also,

Sum of areas = 130π m^2

$\Rightarrow \pi R^2 + \pi r^2 = 130\pi$

$\Rightarrow R^2 + r^2 = 130$ ---(i)

is the required quadratic equation.

(ii)

We have,

$R + r = 14$

$R = 14 - r$

Putting in eqn (i),

$\Rightarrow \quad (14 - r)^2 + r^2 = 130$

$\Rightarrow \quad 196 + r^2 - 28r + r^2 = 130$

$\Rightarrow \quad 2r^2 - 28r + 66 = 0$

$\Rightarrow \quad r^2 - 14r + 33 = 0$

Is the required quadratic equation in r only.

(iii)

We have,

$\Rightarrow \quad r^2 - 14r + 33 = 0$

$\Rightarrow \quad r^2 - 11r - 3r + 33 = 0$

$\Rightarrow \quad r(r - 11) - 3(r - 11) = 0$

$\Rightarrow \quad (r - 11)(r - 3) = 0$

$\Rightarrow$ $r = 11$(rejected) [As $R>r$]

So, $r = 3$ m

Corresponding Area irrigated $= \pi r^2 = 9\pi$ m^2

OR

We have,

$\Rightarrow$ $r^2 - 14r + 33 = 0$

$\Rightarrow$ $r^2 - 11r - 3r + 33 = 0$

$\Rightarrow r(r - 11) - 3(r - 11) = 0$

$\Rightarrow$ $(r - 11)(r - 3) = 0$

$\Rightarrow$ $r = 11$(rejected) [As $R>r$]

So, $r = 3$ m

Now,

$R + r = 14$

$\Rightarrow$ $R + 3 = 14$

$\Rightarrow$ $R = 11$ m

Corresponding area irrigated $= \pi R^2 = 121\pi$ m^2

37. For the given data we have,

Length (in mm)	Frequency (f)	Cumulative Frequency (Cf)
70-80	3	3
80-90	5	8
90-100	9	17
100-110	12	29
110-120	5	34
120-130	4	38
130-140	2	40

(i)

We have,

$N = 40$

$\frac{N}{2} = 20$

So, median class is 100 – 110.

(ii)

We know that, 10 cm = 100 mm

Number of leaves greater than 100 mm

$= 12 + 5 + 4 + 2 = 23$

(iii)

Median class is 100 – 110

So, $l = 100$

$\Rightarrow f = 12, Cf = 17$

$\Rightarrow h = 10$

$$\text{Median} = l + \frac{\left(\frac{N}{2} - Cf\right)}{f} \times h$$

$$\text{Median} = 100 + \frac{(20 - 17)}{12} \times 10$$

$$\text{Median} = 100 + 2.5$$

$$\text{Median} = 102.5$$

OR

We have,

Modal class as 100 – 110

So, $l = 100$

$\Rightarrow f_1 = 12, f_0 = 9, f_2 = 5$

$\Rightarrow h = 10$

We know that,

$$\text{Mode} = l + \frac{f_1 - f_0}{2f_1 - f_0 - f_2} \times h$$

$$\text{Mode} = 100 + \frac{12 - 9}{24 - 9 - 5} \times 10$$

$$\text{Mode} = 100 + 3$$

$$\text{Mode} = 103$$

38.

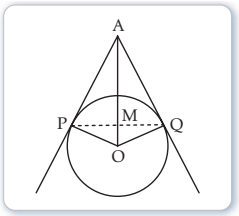

Given that,

AP = 30 cm

$\angle PAQ = 60^\circ$

We have,

AP = AQ = 30 cm (length of tangents are equal)

Also,

$\angle PAO = \frac{1}{2} \times \angle PAQ = \frac{1}{2} \times 60^\circ = 30^\circ$

In ΔAPM,

$\Rightarrow$ $\sin 30^\circ = \frac{PM}{AP}$

$\Rightarrow$ $\frac{1}{2} = \frac{PM}{30}$

$\Rightarrow$ PM = 15 cm

Also, PM = MQ = 15 cm (Chord is bisected by perpendicular from centre)

PQ = 2PM = 30 cm

(i) Length of PQ = 30 cm

(ii) As APOQ is a cyclic quadrilateral,

So, $\angle PAQ + \angle POQ = 180^\circ$

$\Rightarrow 60^\circ + \angle POQ = 180^\circ$

$\Rightarrow \angle POQ = 120^\circ$

(iii)

In ΔAOP,

$\Rightarrow \cos 30^\circ = \frac{AP}{OA}$

$\Rightarrow$ $\frac{\sqrt{3}}{2} = \frac{30}{OA}$

$\Rightarrow$ $OA = \frac{60}{\sqrt{3}}$

$\Rightarrow OA = 20\sqrt{3}$ cm

OR

In ΔAOP,

$\Rightarrow$ $\tan 30^\circ = \frac{OP}{AP}$

$\Rightarrow$ $\frac{1}{\sqrt{3}} = \frac{OP}{30}$

$\Rightarrow$ $OP = \frac{30}{\sqrt{3}}$ cm

$\Rightarrow$ $OP = 10\sqrt{3}$ cm

Radius of mirror $= 10\sqrt{3}$ cm

Delhi Set–2 430/1/2

SECTION–A

1. Option (b) is correct.

LCM of (850,500)

2	850
5	425

2	500
2	250

5	85
17	17
	1

5	125
5	25
5	5
	1

$850 = 17 \times 5^2 \times 2$

$500 = 5^3 \times 2^2$

LCM (850, 500) $= 17 \times 5^3 \times 2^2$

$= 17 \times 500$

8. Option (d) is correct.

There are three possible outcomes where exactly one tail occurs : HHT, HTH and THH each of these outcomes has the same probability, because the coin are fair, So each outcomes has probability of $\frac{1}{2} \times \frac{1}{2} \times \frac{1}{2} = \frac{1}{8}$

The "P" of getting are tail $= 3 \times \frac{1}{8} = \frac{3}{8}$

10. Option (a) is correct.

Outer surface area = lateral surface area of cylinder

$= 2\pi rh$

$= 2 \times \frac{22}{7} \times 7 \times 10 = 440$ sq. units.

11. Option (d) is correct.

Probability of not rolling a 6 (loosing the game) is $1 - \frac{1}{6}$ (probability of getting 6)

$= \frac{5}{6}$

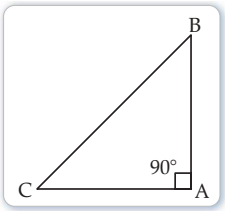

23.

$\tan C = \sqrt{3}$

$\tan C = \tan 60°$

$C = 60°$

$A + B + C = 180°$

[Sum of Angle in a triangle]

$B = 30°$

Now, $\sin B + \cos C - \cos^2 B$

$\Rightarrow \sin 30° + \cos 60° - \cos^2 30°$

$\Rightarrow \frac{1}{2} + \frac{1}{2} - \left(\frac{\sqrt{3}}{2}\right)^2$

$\Rightarrow 1 - \frac{3}{4}$

$\Rightarrow \frac{1}{4}$ **Ans**

24.

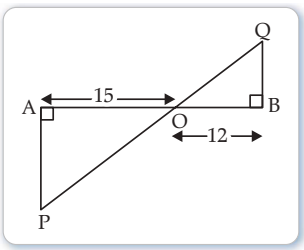

In ΔAOP and ΔBOQ

$\angle A = \angle B = 90°$

$\angle AOP = \angle BOQ$ (Alt. angle)

AA Similarity

$\frac{AO}{OB} = \frac{AP}{BQ}$

$\frac{15}{12} = \frac{10}{BQ} \Rightarrow \frac{3}{12} = \frac{2}{BQ}$

BQ = 8 cm

26. L.H.S

$$\Rightarrow \sqrt{\frac{\sec A - 1}{\sec A + 1} \times \frac{\sec A - 1}{\sec A - 1}} + \sqrt{\frac{\sec A + 1}{\sec A - 1} \times \frac{\sec A + 1}{\sec A + 1}}$$

$$\Rightarrow \sqrt{\frac{(\sec A - 1)^2}{\sec^2 A + 1}} + \sqrt{\frac{(\sec A + 1)^2}{\sec^2 A - 1}}$$

$$\Rightarrow \sqrt{\frac{(\sec A - 1)^2}{\tan^2 A}} + \sqrt{\frac{(\sec^2 A + 1)^2}{\tan^2 A}}$$

$$\Rightarrow \sqrt{\left(\frac{\sec A - 1}{\tan A}\right)^2} + \sqrt{\left(\frac{\sec A + 1}{\tan A}\right)^2}$$

$$\Rightarrow \frac{\sec A - 1}{\tan A} + \frac{\sec A + 1}{\tan A}$$

$$\frac{\sec A - 1 + \sec A + 1}{\tan A} \Rightarrow \frac{2\sec A}{\tan A}$$

$$= \frac{2 \times \frac{1}{\cos A}}{\frac{\sin A}{\cos A}} \qquad \left\{\begin{array}{l} \sec A = \frac{1}{\cos A} \\ \tan A = \frac{\sin A}{\cos A} \end{array}\right\}$$

$$= \frac{2}{\sin A} = 2\text{cosecA}$$ **Hence Proved**

30.

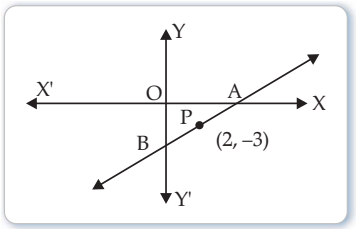

Given AP:PB = 3:1

Using section formula

$X = \frac{x_1 m_2 + x_2 m_1}{m_1 + m_2}$

$Y = \frac{y_1 m_2 + y_2 m_1}{m_1 + m_2}$

X, Y is a coordinate of P(2, –3)

Let coordinate of A $(x_1, 0)$ and coordinate of B $(0, y_2)$

$m_1 = 3, m_2 = 1$

$2 = \frac{x_1 \times 1 + 3 \times 0}{3 + 1}$

$8 = x_1$

$-3 = \frac{3 \times y_2 + 0 \times 1}{3 + 1}$

$-4 = y_2$

Co-ordinate of A (8,0)

Co-ordinate of B (0, – 4)

32.

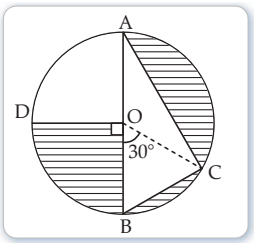

Given AC = 28cm.

BC = 21 cm.

Since $AB^2 = BC^2 + AC^2$

$AB^2 = 28^2+21^2$

$AB^2 = 784 + 441$

$AB = 35$

Radius $= \frac{35}{2}$

Now area of shaded region = Area of circle – area of quadrilateral (AOD) – area of ΔABC

$= \pi r^2 - \frac{1}{4}\pi r^2 - \frac{1}{2} \times BC \times AC$

$= \frac{3}{4}\times\frac{22}{7}\times\frac{35}{2}\times\frac{35}{2} - \frac{1}{2}\times 28\times 21$

$= 427.875 \text{ cm}^2$ **Ans**

35. (i) $S_n = 4n^2 - n$

We know

$a_1 = S_1 \Rightarrow 4(1)^2 - (1) = 3$

$\Rightarrow \quad a_2 = S_2 - S_1$

$= 4(2)^2 - (2) - \{4(1)^2 - 1\}$

$= 4 \times 4 - 2 - \{4 - 1\}$

$= 14 - 3$

$a_2 = 11$

$d = a_2 - a_1$

$d = 11 - 3$

$d = 8$

(ii) $a_1, a + d, a + 2d$

$3, 3+8, 3 + 2\times 8$

AP = 3, 11, 19 ....

(iii) $a = 3, d = 8, a_n = 107$

$a_n = a + (n-1)d$

$\Rightarrow \quad 107 = 3 + (n-1)8$

$\Rightarrow \quad \frac{104}{8} = n - 1$

$= 13 + 1 = n$

$n = 14$

Delhi Set–3 430/1/3

SECTION–A

4. Option (b) is correct

Explanation:

Given that, Curved Surface Area of a right circular cone = 550 sq. cm

Radius of a right circular cone, $r = 7$ cm

To Find: Slant Height of a right circular cone

Curved Surface Area of a right circular cone $= \pi r l$

$550 = \frac{22}{7}\times 7 \times l$

$550 = 22 \times l$

$l = \frac{550}{22} = 25\text{cm}$

∴ Slant Height of a right circular cone, $l = 25$ cm

9. Option (d) is correct

Explanation:

Given that, HCF (96, 404) = 4

To Find: LCM (96, 404)

As we know that,

LCM of two numbers = Product of two numbers / their HCF

$= \frac{96 \times 404}{4}$

$= 9696$

13. Option (d) is correct

Explanation: Probability of an event always lie between 0 and 1.

15. Option (b) is correct

Explanation: Probability of atleast one 6 = 1 – Probability of number 6

Probability of not getting 6 on dice 1 $= \frac{5}{6}$

Probability of not getting 6 on dice 2 $= \frac{5}{6}$

Probability of number 6 = Both dice doesn't get 6

$= \frac{5}{6}\times\frac{5}{6} = \frac{25}{36}$

Probability of atleast one 6 $= 1 - \frac{25}{36} = \frac{11}{36}$

24. Given that

$\sin A = \frac{1}{2}$ and $\cos B = \frac{1}{\sqrt{2}}$

$\cos A = \sqrt{1 - \sin^2 A}$

$= \sqrt{1 - \left(\frac{1}{2}\right)^2} = \sqrt{1 - \frac{1}{4}} = \sqrt{\frac{3}{4}} = \frac{\sqrt{3}}{2}$

$\sin B = \sqrt{1 - \cos^2 B}$

$= \sqrt{1 - \left(\frac{1}{\sqrt{2}}\right)^2} = \sqrt{1 - \frac{1}{2}} = \sqrt{\frac{1}{2}} = \frac{1}{\sqrt{2}}$

$\Rightarrow \sin A \sin B + \cos A \cos B$

$\Rightarrow \quad \frac{1}{2}\times\frac{1}{\sqrt{2}} + \frac{\sqrt{3}}{2}\times\frac{1}{\sqrt{2}}$

$\Rightarrow \quad \frac{1}{2\sqrt{2}} + \frac{\sqrt{3}}{2\sqrt{2}} = \frac{1+\sqrt{3}}{2\sqrt{2}}$

25.

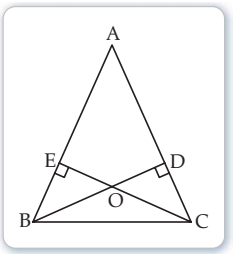

Given that :In Δ ABC, BD and CE are perpendicular to AC and AB respectively.

To Prove: AE×BD=AD×CE

Proof: In ΔADB and Δ AEC

∠A=∠A (Common)

∠ADB = ∠AEC (each 90°)

⇒ ΔADB ~ΔAEC

When two triangles are similar, then their corresponding sides are proportional.

So, $\frac{BD}{CE} = \frac{AD}{AE}$

Hence, BD×AE=AD×CE

29. We have ,

$$\text{LHS} = \sin^6\theta + \cos^6\theta + 3\sin^2\theta\cos^2\theta$$

$$\Rightarrow \left(\sin^2\theta\right)^3 + \left(\cos^2\theta\right)^3 + 3\sin^2\theta\cos^2\theta$$

$$\Rightarrow \left(\sin^2\theta + \cos^2\theta\right)^3 - 3\sin^2\theta\cos^2\theta\left(\sin^2\theta + \cos^2\theta\right) + 3\sin^2\theta\cos^2\theta$$

$$[a^3 + b^3 = (a+b)^3 - 3ab\,(a+b)]$$

$$\Rightarrow 1 - 3\sin^2\theta\cos^2\theta + 3\sin^2\theta\cos^2\theta = 1 = \text{RHS}$$

31. As we know that ,
Diagonals of a parallelogram bisect each other.
Therefore, the coordinates of mid-point of AC are same as the coordinates of mid-point of BD i.e.,
By using mid point formula

$$\left(\frac{x_1+x_2}{2}, \frac{y_1+y_2}{2}\right)$$

$$\left(\frac{2-2}{2}, \frac{-1+b}{2}\right) = \left(\frac{a-3}{2}, \frac{4-2}{2}\right)$$

$$\left(0, \frac{-1+b}{2}\right) = \left(\frac{a-3}{2}, 1\right)$$

$$0 = \frac{a-3}{2}, \frac{-1+b}{2} = 1$$

$\Rightarrow 0 = a - 3$, $-1+b = 2$

$\Rightarrow a = 3$, $b = 3$

Also,
Length of the Sides of parallelogram

$$\Rightarrow \quad AB = \sqrt{(x_2-x_1)^2 + (y_2-y_1)^2}$$

$$\Rightarrow \quad \sqrt{(3-2)^2 + (4+1)^2}$$

$$= \sqrt{26}$$

AB = CD

[Pair of opposite sides of parallelogram are equal)

$$\Rightarrow \quad CD = \sqrt{26}$$

$$\Rightarrow \quad BC = \sqrt{(-2-3)^2 + (3-4)^2}$$

$$= \sqrt{26}$$

$\therefore$ BC = AD

$\Rightarrow$ AD $= \sqrt{26}$

Hence, AB = BC = CD = DA = $\sqrt{26}$

32.

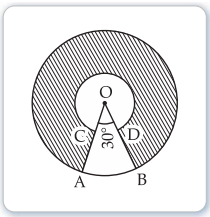

Area of Region ABCD = Area of bigger sector - Area of smaller sector

$$= \left(\frac{30}{360}\times\frac{22}{7}\times 14\times 14 - \frac{30}{360}\times\frac{22}{7}\times 7\times 7\right)$$

$$= \left(\frac{1}{12}\times 22\times 2\times 14 - \frac{1}{12}\times 22\times 7\right)$$

$$= \frac{1}{12}\times 22\times(28-7)$$

$$= \frac{1}{12}\times 22\times 21$$

$$= \frac{77}{2}\text{ sq.cm}$$

Area of circular ring $= \left(\frac{22}{7}\times 14\times 14 - \frac{22}{7}\times 7\times 7\right)$

$$= (22\times 14\times 2 - 22\times 7\times 1)$$

$$= 22\times 21 = 462\text{sq.cm}$$

Hence, Required shaded area $= 462 - \frac{77}{2}$
$= 462 - 38.5 = 423.5$sq.cm

34. Let a and d be the first term and the common difference of an A.P. respectively .
$n = 50$
Given , sum of first 10 terms = 250

$$S_n = \frac{n}{2}[2a + (n-1)d]$$

$$250 = \frac{10}{2}[2a + 9d]$$

$2a + 9d = 50$ ... (1)

15th term from the last $= (50 - 15 + 1)^{th} = 36^{th}$ term from the beginning.

$a_{36} = a + 35d$

Sum of last 15 terms = 2625

$S_{50} - S_{35} = 2565$

$$\frac{50}{2}[2a + (50-1)d] - \frac{35}{2}[2a + (35-1)d] = 2625$$

$$25(2a + 49d) - \frac{35}{2}(2a + 34d) = 2625$$

$$5(2a + 49d) - \frac{7}{2}(2a + 34d) = 525$$

$$10a + 245d - 7a - 119d = 525$$

$$3a + 126d = 525$$

$a + 42d = 175$ ... (2)

From eq (1) & eq (2), we get

$\Rightarrow \quad 2a + 9d = 20$

$\Rightarrow \quad 2a + 84d = 350$

$\Rightarrow \quad -75d = -300$

$$\Rightarrow \quad d = \frac{300}{75} = 4$$

By putting the value of d in (1), we get

$\Rightarrow \quad 2a + 9\times 4 = 50$

$\Rightarrow \quad 2a = 50 - 36$

$\Rightarrow \quad 2a = 14$

$\Rightarrow \quad a = 7$

$\therefore$ Required A.P. is $a, a+d, a+2d, a+3d$, ... $a+49d$
= 7, 11 ,15 , 19, ..., 203

Outside Delhi Set–1 **430/2/1**

SECTION–A

1. **Option (a) is correct.**
Explanation: Smallest 2- digit number = 10
Smallest composite number = 4
Now, Prime factorization of 4 = 2 × 2
Prime factorization of 10 = 2 × 5
∴ H.C.F of (4, 10) = 2.

2. **Option (c) is correct.**
Explanation: Given, $x + y - 4 = 0$
$2x + ky - 8 = 0$
Here, $a_1 = 1 \quad b_1 = 1 \quad c_1 = -4$
And, $a_2 = 2 \quad b_2 = k \quad c_2 = -8$
For infinitely many solutions: $\frac{a_1}{a_2} = \frac{b_1}{b_2} = \frac{c_1}{c_2}$
Substituting, the value we get $\frac{1}{2} = \frac{1}{k} = \frac{-4}{-8}$
Thus, $\frac{1}{2} = \frac{1}{k} \Rightarrow k = 2$
or $\frac{1}{k} = \frac{-4}{-8} \Rightarrow k = 2$
Thus, value of $k = 2$ for infinitely many solutions.

3. **Option (c) is correct.**
Explanation: To determine which of the equations has 2 as a root, we substitute $x = 2$ into each equation:
(a) $x^2 - 4x + 5$
By substituting $x = 2$ we get,
$2^2 - 4 \times 2 + 5$
$= 4 - 8 + 5$
$= 9 - 8 = 1$
Therefore, 2 is not a root of this equation.
(b) $x^2 + 3x - 12$
By substituting $x = 2$ we get,
$2^2 + 3 \times 2 - 12$
$4 + 6 - 12 = 10 - 12 = -2$
Therefore, 2 is not a root of this equation.
(c) $2x^2 - 7x + 6$
By substituting $x = 2$ we get,
$2 \times 2^2 - 7 \times 2 + 6$
$= 8 - 14 + 6$
$= 14 - 14 = 0$
Therefore, 2 is a root of this equation
(d) $3x^2 - 6x - 2$
By substituting $x = 2$ we get,
$3 \times 2^2 - 6 \times 2 - 2$
$= 12 - 12 - 2$
$= 12 - 14 = -2.$
Therefore, 2 is not a root of this equation.
Hence, Equation (c) has 2 as root.

4. **Option (d) is correct.**
Explanation: $d = -4, a_7 = 4$
$t_n = a + (n-1)d$
$a_7 = a + (7-1) - 4$
$4 = a + (-24)$
$4 + 24 = a$
$\Rightarrow \quad a = 28.$

5. **Option (b) is correct.**
Explanation: The distance of a point $P(x, y)$ from origin is
$$\sqrt{(x^2 + y^2)}$$
Substitute $x = 5$ and $y = 4$ we get,
$$\sqrt{(5^2 + 4^2)} = \sqrt{(25 + 16)} = \sqrt{41}$$

6. **Option (b) is correct.**

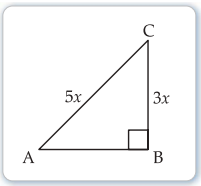

Explanation: We have, $\sin A = \frac{3}{5}$
As, $\sin A = \frac{P}{h}$

Let perpendicular = $3x$ and hypotenuse = $5x$
Also let ABC be a right angled Δ.
$5x \qquad 3x$
A B

$AC = \sqrt{AB^2 + BC^2}$ (By using Pythagoras theorem)
$5x = \sqrt{AB^2 + (3x)^2}$
$(5x)^2 = AB^2 + 9x^2$
$AB^2 = 25x^2 - 9x^2$
$AB^2 = 16x^2$
$\Rightarrow \quad AB = 4x$
Thus, Base = $4x$
Hence, $\cot A = \frac{B}{P} = \frac{4x}{3x} = \frac{4}{3}$

7. **Option (d) is correct.**
Explanation:
$$\frac{1 + \tan^2 A}{1 + \cot^2 A} = \frac{1 + \frac{\sin^2 A}{\cos^2 A}}{1 + \frac{\cos^2 A}{\sin^2 A}}$$
$$= \frac{\frac{\cos^2 A + \sin^2 A}{\cos^2 A}}{\frac{\sin^2 A + \cos^2 A}{\sin^2 A}} = \frac{\frac{1}{\cos^2 A}}{\frac{1}{\sin^2 A}}$$
$$= \frac{\sin^2 A}{\cos^2 A} = \tan^2 A$$
$$\therefore \quad \frac{1 + \tan^2 A}{1 + \cot^2 A} = \tan^2 A.$$

8. Option (c) is correct.

Explanation: $\dfrac{2\tan 30°}{1-\tan^2 30°}$

As, $\tan 30° = \dfrac{1}{\sqrt{3}}$

By substituting the value we get,

$$= \frac{2\times\frac{1}{\sqrt{3}}}{1-\left(\frac{1}{\sqrt{3}}\right)^2}$$

$$= \frac{\frac{2}{\sqrt{3}}}{\frac{3-1}{3}} = \frac{3}{\sqrt{3}} = \frac{3\sqrt{3}}{3} = \sqrt{3}$$

And, $\sqrt{3} = \tan 60°$.

9. Option (a) is correct.

Explanation: Given: Sum of zeroes = – 5 and product = 6

According to quadratic polynomial $ax^2 + bx + c$,

Sum of roots $= -\dfrac{b}{a} = -\dfrac{-5}{1}$

Product of roots $= \dfrac{c}{a} = 6$

Thus, $a = 1$, $b = 5$ and $c = 6$

By substituting value in quadratic polynomial we get,

$1x^2 + (5)x + 6 \quad = x^2 + 5x + 6$.

10. Option (c) is correct.

Explanation: Quadratic polynomial is in form of $ax^2 + bx + c = 0$

So, zeroes of polynomial is given by

$$x = \frac{-b \pm \sqrt{b^2 - 4ac}}{2a}$$

$$\Rightarrow \quad x = \frac{11 \pm \sqrt{(-11)^2 - 4\times 3\times -4}}{2\times 3}$$

$$= \frac{-11 \pm \sqrt{121+48}}{6} = \frac{-11 \pm \sqrt{169}}{6}$$

$$= \frac{-11 \pm 13}{6} = \frac{-11+13}{6} = \frac{2}{6} = \frac{1}{3}$$

$$= \frac{-11-13}{6} = \frac{-24}{6} = -4$$

Thus, zeroes of polynomial $= \left(\dfrac{1}{3}, -4\right)$

11. Option (c) is correct.

Explanation: Modal class is the one having highest frequency.

Here, highest frequency = 22 days

So modal class = 0 – 10

Now, Cumulative frequency table is:

Class - Interval	Frequency	Cumulative Frequency
0 - 10	22	22
10 - 20	10	32
20 - 30	8	40
30 - 40	15	55
40 - 50	5	60
50 - 60	6	66

Since total frequency is 66.

$\dfrac{N}{2} = 33$

And cumulative frequency greater than or equal to 33 lies in class 20-30.

So, median class is 20-30.

$\therefore$ Upper limit of median class is 30

Thus, difference between upper limits of modal and median classes is

= 30 – 10 = 20.

12. Option (c) is correct.

Explanation: As, probability of an event is always greater than equal to 0 and less than equal to 1.

It means probability lies between 0 and 1.

Therefore correct option is c.

13. Option (b) is correct.

Explanation: Total surface area of solid hemisphere = $3\pi r^2$

Given: radius = 7cm

$\Rightarrow \quad$ TSA $= 3 \times \pi \times 7 \times 7$

$= 147\pi \text{ cm}^2$

14. Option (b) is correct.

Explanation:

Given: radius = 21cm

Central angle $\angle AOB = 120°$

Area of minor sector $= \dfrac{\theta}{360°}\pi r^2 = \dfrac{120°}{360°}\times\dfrac{22}{7}\times 21\times 21$

$= 462 \text{ cm}^2$

Area of circle $= \pi r^2 = \dfrac{22}{7}\times 21\times 21 = 1386 \text{ cm}^2$

So, Area of major sector = 1386 – 462 = 924 cm^2

$\Rightarrow$Difference of the areas of a minor sector and its corresponding major sector

= 924 – 462 = 462 cm^2

15. Option (d) is correct.

Explanation: The graph of a pair of linear equations $a_1x + b_1y = c_1$ and $a_2x + b_2y = c_2$ in two variables x and y represents parallel lines, if

$$\frac{a_1}{a_2} = \frac{b_1}{b_2} \neq \frac{c_1}{c_2}$$

16.

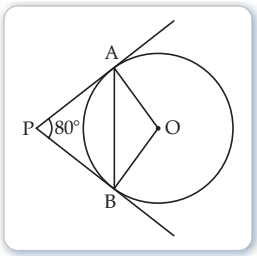

Option (a) is correct.

***Explanation*:**

In ΔOAB , we have

OA = OB (radii of same circle)

$\therefore \angle ABO = \angle BAO$ (Angles opposite to equal sides are equal)

As PA and PB are tangents from a point P to a circle with centre O.

So, $\angle OAP = 90°$

Similarly, $\angle OBP = 90°$

($\because$ tangents drawn from an external point to a circle are perpendicular to the circle)

Now, in quadrilateral PAOB,

$\angle P + \angle A + \angle O + \angle B = 360°$

$\Rightarrow \angle 80° + 90° + \angle O + 90° = 360°$

$\Rightarrow \angle O = 360° - (90° + 90° + 80°)$

$\angle O = 100°$

Again, in ΔOAB,

$\angle O + \angle ABO + \angle BAO = 180°$ (Angle sum property)

$100° + \angle ABO + \angle BAO = 180°$ ($\because \angle ABO = \angle BAO$)

$\Rightarrow 2\angle ABO = 180° - 100° = 80°$

$\Rightarrow \angle ABO = 40°$

17. Option (a) is correct.

18. Option (c) is correct.

***Explanation*:**

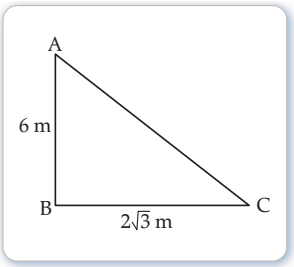

In right ΔABC, $\angle B = 90°$

$$\tan\theta = \frac{AB}{BC} = \frac{6}{2\sqrt{3}} = \sqrt{3} = \tan 60°$$

$\Rightarrow \theta = 60°$

19. Option (c) is correct.

Explanation: In case of Assertion:

According to Thales theorem If a line is drawn parallel to one side of a triangle intersecting the other two sides in distinct points, then the other two sides are divided in the same ratio.

So, Assertion is true.

In case of reason:

Parallel lines can be drawn along any side of the triangle.

So, reason is false.

20. Option (a) is correct.

Explanation: In case of Assertion:

The point (0,4) has an x-coordinate = 0, which means that point lies on y-axis,

So, assertion is true.

In case of Reason:

The x- coordinate of a point, lying on y-axis is zero, because x- coordinate represents The distance of the point from y-axis is zero.

Therefore, both assertion and reason are true and reason is the correct explanation of assertion.

SECTION–B

21. Prime Factorisation of

$84 = 2 \times 2 \times 3 \times 7$

$144 = 2 \times 2 \times 2 \times 2 \times 3 \times 3$

So, HCF of 84 and 144 $= 2\times2\times3$

$= 12$

22. (a) Let two natural numbers $= x$ and y

Given sum $\Rightarrow x+y=70$ ....(i)

Difference $= x - y = 10$ ...(ii)

By solving Equation Simultaneously we get,

$$\begin{array}{rl} x + y & = 70 \\ x - y & = 10 \\ - \quad + & \quad - \\ \hline 2y & = 60 \\ \hline y & = 30 \end{array}$$

Substituting value of y in equation (i) is we get,

$x + 30 = 70$

$x = 40$

Thus, Natural Numbers = 40 and 30

OR

(b) Given:- $x - 3y = 7$ ... (i)

$3x - 3y = 5$ ... (ii)

Solving equations and (i) and (ii) simultaneously we get,

$$\begin{array}{rl} x - 3y & = 7 \\ 3x - 3y & = 5 \\ - \quad + & \quad - \\ \hline -2x & = (2) \\ x & = (-1) \end{array}$$

Now, substitute value of x in equation (i) we get

$-1 - 3y = 7$

$\Rightarrow -3y = 7 + 1$

$\Rightarrow -3y = 8$

$\therefore \quad y = \frac{-8}{3}$

Hence, $x = -1$ and $y = \frac{-8}{3}$

23. Numbers of defective Pens = 15

Number of Good Pens = 145

Total Number of Pens = 15+145

= 160

Probability that pen taken out is good one

$$= \frac{\text{Number of Possible outcomes}}{\text{Total Number of favourable outcomes}}$$

$\Rightarrow \frac{145}{160} = \frac{29}{32}$.

Thus, Probability of good pen $= \frac{29}{32}$.

24. (a)

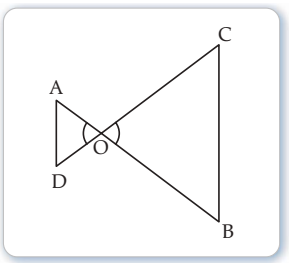

Given:- $OA \times OB = OC \times OD$

To Prove:- $\Delta AOD \sim \Delta COB$

Proof:– $OA \times OB = OC \times OD$

$\Rightarrow \frac{OA}{OC} = \frac{OD}{OB}$ .... (i)

Now, In ΔAOD and ΔBOC

$\frac{OA}{OC} = \frac{OD}{OB}$ (From (i))

$\angle AOD = \angle BOC$ (vertically opposite $\angle$s)

$\therefore$ $\Delta AOD \sim \Delta BOC$ (SAS similarity)

OR

(b)

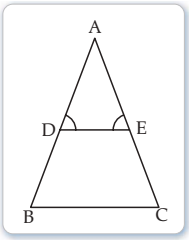

Given:- $\angle D = \angle E$

$$\frac{AD}{BD} = \frac{AE}{EC}$$

To Prove: ΔABC is isosceles

Proof: In ΔADE

$\angle D = \angle E$ … (i)

And, $\frac{AD}{BD} = \frac{AE}{EC}$ (given)

$\therefore \frac{DE}{BC}$ (By converse of B.P.T)

In ΔABC

$\angle D = \angle B$ [Corresponding's are equal]

$\angle E = \angle C$

Thus $\angle B = \angle C$ (from (i))

$\therefore$ AB = AC (sides opposite to equal angles) are equal

Hence, ΔABC is isosceles.

25.

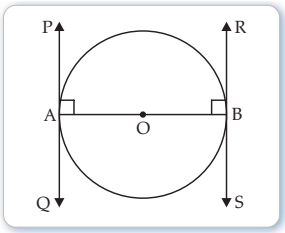

Given:- PQ and RS are tangents. AB is diameter

To Prove:- PQ || RS

Proof: OA $\perp$ PQ

OB $\perp$ RS (As, tangents are perpendicular to radius)

$\therefore \angle OAP = 90°, \angle OBR = 90°$

$\Rightarrow \angle OAP + \angle OBR = 90° + 90° = 180°$

If, Co-interior angles are supplementary lines are parallel to each other.

PQ || RS

Hence Proved.

SECTION–C

26. Total Outcomes $6^2 = 36$.

(a) An even number on both the dice

Possible outcome $\Rightarrow$ (2,2) (2,4) (2,6)
(4,2) (4,4) (4,6)
(6,2) (6,4) (6,6)
$\Rightarrow 9$

$\therefore P(E_1) \Rightarrow \frac{9}{36} = \frac{1}{4}$

(b) The sum of two numbers more than 9

Possible Outcome $\Rightarrow$ (4,6) (5,5) (5,6)
(6,4) (6,5) (6,6)
= 6

$\therefore P(E_2) = \frac{6}{36} = \frac{1}{6}$

27.

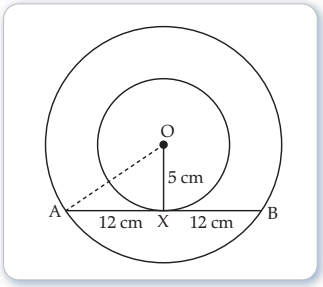

(a) Given:- OX = 5 cm

AB = 24 cm

To find:- OA (Radius of Larger Circle)

Solution:- OX $\perp$ AB ($\because$ Radius drawn from the centre of a circle is $\perp$ to the Chord) … (i)

And, X is mid point of AB

($\because$ Perpendicular drawn from the centre of a circle to the chord bisects the chord) … (ii)

From (i) and (ii)

ΔOAX is a right angled triangle

$\angle OXA = 90°$

AX = 12 cm

By Using Pythagoras theorem.

$OA^2 = OX^2 + AX^2$
$= 5^2 + 12^2$
$= 25+144$
$=169$

OA = 13 cm.

OR

(b)

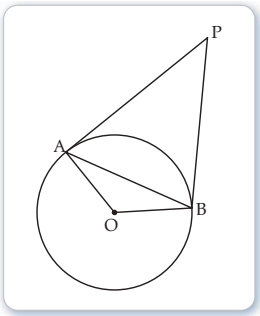

Given: - PA and PB are tangents

To Prove:- $\angle AOB + \angle APB = 180°$

Proof;- OA $\perp$ PA

BO $\perp$ PB

[Radius of the circle is $\perp$ to the tangent.]

$\therefore \angle OAP = 90°$ and $\angle OBP = 90°$

In Quadrilateral POAB,

$\angle AOB + \angle OAP + \angle OBP + \angle APB = 360°$

(sum of all $\angle$s of a quadrilateral = 180°)

$\Rightarrow \quad \angle AOB + 90° + 90° + \angle APB = 360°$

$\Rightarrow \quad \angle AOB + \angle APB = 360° - 180°$

$\Rightarrow \quad \angle AOB + \angle APB = 180°$

Hence Proved.

28. Let us assume, to the contrary that $7-3\sqrt{5}$ is rational

$\Rightarrow 7-3\sqrt{5}=\frac{p}{q}$ where p and q are co-primes and $q \neq 0$

$\Rightarrow \sqrt{5}=\frac{p-7q}{-3q}$

$\Rightarrow \sqrt{5}=\frac{7q-p}{3q}$

Since p and q are integers

$\therefore \frac{7q-p}{3q}$ is a rational number

$\therefore \sqrt{5}$ is a rational number which is contradiction as $\sqrt{5}$ is an irrational number.

Hence, our assumption is wrong and hence $7-3\sqrt{5}$ is an irrational number.

29. (a) Given that α and β are zeroes of the Quadratic Polynomial x^2-3x+2

$\therefore$ Sum of roots $(\alpha+\beta)=\frac{-b}{a}=\frac{-(-3)}{1}=3$

& Product of roots $(\alpha\beta)=\frac{c}{a}=\frac{2}{1}=2$

Quadratic Polynomial whose zeroes are $2\alpha+1$ and $2\beta+1$ is:

Sum of roots $=2\alpha+1+2\beta+1=2\alpha+2\beta+2$
$=2(\alpha+\beta+1)$
$=2(3+1)$ $[\because \alpha+\beta=3]$

Product of roots $=(2\alpha+1)(2\beta+1)$
$=4\alpha\beta+2\alpha+2\beta+1$
$=4\alpha\beta+2(\alpha+\beta)+1$
$=4\times 2+2(3)+1$
$=8+6+1$
$\Rightarrow$ $=15$

($\because \alpha\beta=2$ & $\alpha+\beta=3$ from above)

$\therefore$ Quadratic Polynomial $\Rightarrow x^2-$ (Sum of the roots x + Product) $=0$

$\Rightarrow = x^2-8x+15=0.$

OR

(b) Given, Polynomial is $4x^2-4x+1$

$\Rightarrow 4x^2-2x-2x+1$

$\Rightarrow 2x(2x-1)-1(2x-1)$

$\Rightarrow (2x-1)(2x-1)$

$\Rightarrow x=\frac{1}{2}$

Hence, zeroes of given Polynomial is $x=\frac{1}{2}$

On comparing equation (i) with $ax^2+bx+c=0$, we get $a=4$, $b=-4$ and $c=1$

Now, sum of zeroes $=\frac{-b}{a}=\frac{-(-4)}{4}=1$

Product of zeroes $=\frac{c}{a}=\frac{1}{4}$

which Matches with:

Sum of the zero $=\frac{1}{2}+\frac{1}{2}=\frac{2}{2}=1$

Product of the zero $=\frac{1}{2}\times\frac{1}{2}=\frac{1}{4}$

Hence verified

30. Given :- $\frac{\tan\theta}{1-\cot\theta}+\frac{\cot\theta}{1-\tan\theta}=1+\sec\theta\,\text{cosec}\theta$

LHS $\Rightarrow \frac{\tan\theta}{1-\frac{1}{\tan\theta}}+\frac{\frac{1}{\tan\theta}}{1-\tan\theta}$

$\Rightarrow \frac{\tan^2\theta}{\tan\theta-1}-\frac{1}{\tan\theta(\tan\theta-1)}$

$\Rightarrow \frac{\tan^3\theta-1}{\tan\theta\,(\tan\theta-1)}$

$\Rightarrow \frac{(\tan\theta-1)(\tan^2\theta+\tan\theta+1)}{\tan\theta\,(\tan\theta-1)}$

$\Rightarrow \frac{\tan^2\theta+\tan\theta+1}{\tan\theta}$

$\Rightarrow \tan\theta+1+\frac{1}{\tan\theta}$

$\Rightarrow \tan\theta+1+\cot\theta$

$\Rightarrow \frac{\sin\theta}{\cos\theta}+\frac{\cos\theta}{\sin\theta}+1$

$\Rightarrow \frac{\sin^2\theta+\cos^2\theta}{\cos\theta\sin\theta}+1$ $\left(\because \tan\theta=\frac{\sin\theta}{\cos\theta}\ \&\ \cot\theta=\frac{\cos\theta}{\sin\theta}\right)$

$\Rightarrow \frac{1}{\cos\theta\sin\theta}+1$ $(\because \sin^2\theta+\cos^2\theta=1)$

$\Rightarrow 1+\sec\theta\cdot\text{cosec}\theta$ $\left(\because \frac{1}{\cos\theta}=\sec\theta\ \&\ \frac{1}{\sin\theta}=\text{cosec}\theta\right)$

Hence Proved.

31. $\Rightarrow$ Given:

Radius of Blades = 21cm

Centre Angle (θ) = 120°

Area of sector cleaned by blade $=r^2\,\frac{\theta\times\pi}{360°}$

Total area cleaned by two wipers

$=2\times\frac{\theta}{360°}\times\pi r^2$

$=2\times\frac{120°}{360°}\times\frac{22}{7}\times 21\times 21$

$=924\text{ cm}^2.$

$\therefore$ Area cleaned by both wipers is 924 cm^2.

SECTION–D

32. Let Number of toys produced $=x$

Cost of Production of each toy = ₹$(55-x)$

Total Cost of Production = ₹750

$\Rightarrow x(55-x)=750$

$\Rightarrow 55x-x^2=750$

$\Rightarrow x^2-55x+750=0$

$\Rightarrow x^2-25x-30x+750=0$

$\Rightarrow x(x-25)-30(x-25)=0$

$(x-25)(x-30)=0$

So, $x=25$ and 30

Hence, the number of toys will be either 25 or 30.

33.

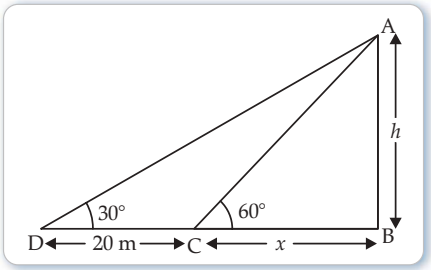

According to the figure.
In Right ΔABD

$$\tan 30° = \frac{AB}{BC + CD}$$

$$\frac{1}{\sqrt{3}} = \frac{h}{x + 20}$$

Now, In right ΔABC

$$\tan 60° = \frac{AB}{BC}$$

$$\sqrt{3} = \frac{h}{x} \quad .....(i)$$

$$x\sqrt{3} = h \quad .... (ii)$$

Substitute value of 'h' in equation (i)

$$x + 20 = h\sqrt{3}$$

$$\Rightarrow \quad x + 20 = x\sqrt{3} \times \sqrt{3}$$

$$\Rightarrow \quad x + 20 = 3x$$

$$\Rightarrow \quad 2x = 20$$

$$\Rightarrow \quad x = 10$$

Substitute value of x in equation (ii)

$$10\sqrt{3} = h$$

Hence, height of tower = $10\sqrt{3}$m
And, width of Canal = 10m. (1)

34.

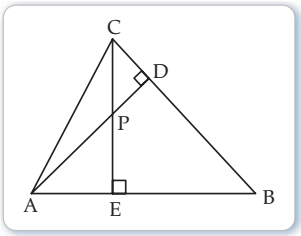

Given: $CE \perp AB$
$AD \perp BC$
To Prove: $\Delta AEP \sim \Delta CDP$
(ii) $\Delta ABD \sim \Delta CBE$
(iii) $\Delta AEP \sim \Delta ADB$

Proof: In ΔAEP and ΔCDP
$\angle APE = \angle CPD$ (vertically opposite $\angle$s are equal)
And, $\angle AEP = \angle PDC = 90°$ (given)
$\therefore \Delta AEP \sim \Delta CDP$ (By A.A criterion)

(ii) In ΔABD and ΔCBE
$\angle B = \angle B$ (Common)
$\angle ADB = \angle CEB = 90°$ (Given)
$\therefore \Delta ABD \sim \Delta CBE$ (By AA criterion)

(iii) In ΔAEP and ΔADB
$\angle A = \angle A$ (Common)
$\angle AEP = \angle ADB = 90°$ (Given)
$\therefore \Delta AEP \sim \Delta ADB$ (By AA criterion)

OR

(b)

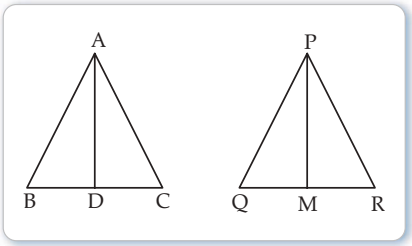

Given: $\Delta ABC \sim \Delta PQR$

To Prove:- $\frac{AB}{PQ} = \frac{AD}{PM}$
Proof:- $\Delta ABC \sim \Delta PQR$ (Given)

$$\therefore \frac{AB}{PQ} = \frac{BC}{QR} = \frac{AC}{PR}$$

($\because$ If two triangles are similar, then their Corresponding sides are in same ratio)
$\Rightarrow \angle A = \angle P, \angle B = \angle Q$ and $\angle C = \angle R$
Now, since P and M are mid points of BC and QR respectively.
$\therefore$ BC = 2BD and QR = 2QM

$$\Rightarrow \frac{AB}{PQ} = \frac{2BD}{2MQ} = \frac{AC}{PR}$$

$$\Rightarrow \frac{AB}{PQ} = \frac{BD}{MQ} = \frac{AC}{PR} \quad \ldots (i)$$

In ΔABD and ΔPQM

$$\frac{AB}{PQ} = \frac{BD}{QM} \text{ (from i)}$$

$\angle B = \angle Q$ (Proved above)
$\therefore \Delta ABD \sim \Delta PQM$ (By SAS criterion)

Thus, $\frac{AB}{PQ} = \frac{AD}{PM}$

Hence, Proved.

35. **(a)** Givens:-
Height of cuboid = 7 m
Length of cuboid = 20 m
Width of cuboid = 14 m.

Radius of cylinder = $\frac{14}{2}$ = 7 m.

Height of cylinder = 20 m
volume of air inside the industry = volume of cuboid + volume of half Cylinder.
Volume of cuboid = $7 \times 14 \times 20$
= $1960m^3$

volume of cylinder = $\frac{1}{2} \times \frac{22}{7} \times 7 \times 7 \times 20$
= $1540m^3$

Thus, volume of air inside the industry
= 1960 + 1540
= $3500m^3$
Total space occupied by machinery = $400m^3$
$\therefore$ Space left in the industry = 3500 – 400
= $3100m^3$

OR

(b)

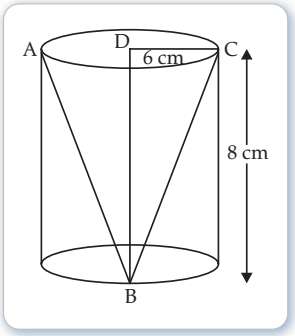

Given:- For Cylinder and cone
Height = 8 cm

Radius = 6cm

Slant height of cane

$\Rightarrow BC^2 = BD^2 + DC^2$

$= 8^2 + 6^2$

$= 64 + 36$

$BC^2 = 100$

BC = 10 cm. (2)

Total surface area of remaining solid

= CSA of cylinder + area of base + CSA of cone

$= 2\pi rh + \pi r^2 + \pi rl$

$= 2 \times \pi \times 6 \times 8 + \pi \times 6 \times 6 + \pi \times 6 \times 10$

$= 96\pi + 36\pi + 60\pi$

$= 192\pi$

$= 192 \times 3{\cdot}14$

$= 602.88 \text{ cm}^2$

SECTION–E

36. Given:-

Saving is increased by one ₹5 coin daily

So, Rehan's mother input = 5, 10, 15…

Number of coins on each day = 1,2,3,4…

Here AP is formed

So, $a = 1, d = 1$

(i) As number of coins are increasing by One daily.

So number of coins added on 8th day = 8.

(ii) As one ₹5 coin is added daily money after

8 days $\Rightarrow S_8 = \frac{n}{2}[2a + (n-1)d]$

$= \frac{8}{2}[2 \times 1 + (8-1)1]$

$= 4[2 + 7]$

$= 36$

Total money in 8 days = 36 × 5

= ₹ 180

(iii) (a) Number of coins Piggy bank can hold

= 120

$\therefore S_n \le 120$

where $S_n = \frac{n}{2}[2a + (n-1)d]$

$\Rightarrow S_n = \frac{n}{2}[2 \times 1 + (n-1)1]$

$\Rightarrow \frac{n}{2}[2 + (n-1)] = 120$

$\Rightarrow \frac{n}{2}[2 + n - 1] = 120$

$= \frac{n}{2}[1 + n] = 120$

$= \frac{n}{2} + \frac{n^2}{2} = 120$

$= n^2 + n = 240$

$= n^2 + n - 240 = 0$

$= n^2 + 16n - 15n - 240 = 0$

$= n(n+16) - 15(n+16) = 0$

$= (n+16)(n-15) = 0$

$\Rightarrow n = -16$ and $n = 15$

Therefore, she can put coins for 15 days.

OR

For Amount 5, 10, 15…

AP = 5, 10, 15 …

$\Rightarrow a = 5$ and $d = 5, n = 15$.

$S_n = \frac{n}{2}[2a + (n-1)d]$

$S_n = \frac{15}{2}[2 \times 5 + (15-1)5]$

$= \frac{15}{2}[10 + 70]$

$= \frac{15}{2} \times 80$

= ₹600 (2)

∴ Total money solved = ₹600

37.

Number of heart beats per minute	Number of women (f)	Cumulative frequency
65-68	2	2
68-71	4	6
71-74	3	9
74-77	8	17
77-80	7	24
80-83	4	28
83-86	2	30
	$\sum(f) = 30$	

Number of women having heart beat in range 68-77

$\Rightarrow 4 + 3 + 8$

= 15 ...(i)

(ii) Total Freq. = 30

$\frac{N}{2} = \frac{30}{2} = 15$

Since Cumulative Frequency greater than or equal to 15 is lies in class Interval 74-77

∴ Median class of heart beats = 74-77.

(iii) (a) Mode $= l + \left(\frac{f_1 - f_0}{2f_1 - f_0 - f_2}\right) \times h$

where,

Modal class having highest frequency = 74-77

$l = 74$

$h = 3$

$f_1 = 8$

$f_0 = 3$

$f_2 = 7$

Thus, Mode $= 74 + \left(\frac{8-3}{2\times 8-3-7}\right)\times 3$

$= 74 + \frac{5}{6}\times 3$

$= 74 + \frac{5}{2} = \frac{148+5}{2}$

$= \frac{153}{2} = 76.5$

OR

(b) Here N = $\Sigma f = 30$.

$\therefore \frac{N}{2} = \frac{30}{2} = 15$

So, median class is 74-77.

lower limit of median class, $l = 74$

Class size $h = 3$

Cumulative frequency Preceding class, $Cf = 9$

Frequency of medias class $= f = 8$

Median $= l + \frac{\left(\frac{N}{2} - Cf\right)}{f}\times h$

$= 74 + \frac{\left(\frac{30}{2} - 9\right)}{8}\times 3$

$= 74 + \frac{(15-9)}{8}\times 3$

$= 74 + \frac{6}{8}\times 3$

$= 74 + \frac{18}{8}$

$= 74 + 2.25$

$= 76.25.$

38. As per given figure

(i) Co-ordinates of A = (1, 9)

Co-ordinates of B = (5,13)

(ii) Mid-point of line segment $= \left(\frac{x_1+x_2}{2}, \frac{y_1+y_2}{2}\right)$

Coordinates of C = (9,13)

Coordinates of D = (13,9)

Thus, mid point $= \left[\left(\frac{9+13}{2}\right)\left(\frac{13+9}{2}\right)\right]$

$= \left(\frac{22}{2}, \frac{22}{2}\right)$

$= (11, 11)$

(iii) (a) Distance between two points

$= \sqrt{(x_2-x_1)^2 + (y_2-y_1)^2}$

Here Coordinates of M (5, 11)

Coordinates of Q (9, 3)

Distance between M and Q

$d = \sqrt{(9-5)^2 + (3-11)^2}$

$= \sqrt{(4)^2 + (-8)^2}$

$= \sqrt{16+64}$

$= \sqrt{80}$

$= 4\sqrt{5}$

OR

(iii) (b) Coordinates of point which divides the line segment joining M and N in the ratio 1: 3 internally.

$x = \left(\frac{mx_2+nx_1}{m+n}\right), y = \left(\frac{my_2+ny_1}{m+n}\right)$

Co-ordinates of M = (5, 11)

Coordinates of N = (9,11)

$x = \left(\frac{1\times 9+3\times 5}{1+3}\right)$

$= \frac{9+15}{4} = \frac{24}{4} = 6$

$y = \left(\frac{1\times 11+3\times 11}{1+3}\right) = \left(\frac{11+33}{4}\right)$

$= \frac{44}{4} = 11.$

Thus Coordinates of point = (6, 11)

Outside Delhi Set– 2 430/2/2

SECTION–A

5. Option (c) is correct

Given, $\sin^2\theta = \frac{3}{4}$

$\Rightarrow \sin\theta = \pm\frac{\sqrt{3}}{2}$

$\Rightarrow \sin\theta = \frac{\sqrt{3}}{2}$ or $\sin\theta = -\frac{\sqrt{3}}{2}$

$\sin\theta = \sin 60°$ (Since $\sin 60° = \frac{\sqrt{3}}{2}$)

$\Rightarrow \theta = 60°$

(Case $\sin\theta = -\frac{\sqrt{3}}{2}$ is not included in our solution because in this case $\theta > 90°$and as per the syllabus we will restrict our discussion to acute angle and right angle only.)

6. Option (b) is correct

The given polynomial is $3x^2 - 5x - 2$

To find the zeroes of the given polynomial let, $3x^2 - 5x - 2 = 0$

$\Rightarrow 3x^2 - 6x + x - 2 = 0$

$\Rightarrow 3x(x-2) + 1(x-2) = 0$

$\Rightarrow (x-2)(3x+1) = 0$

$\Rightarrow x - 2 = 0$ or $3x + 1 = 0$

$\Rightarrow x = 2$ or $x = \frac{-1}{3}$

Therefore, the zeroes of the given polynomial are $\frac{-1}{3}$ and 2.

7.

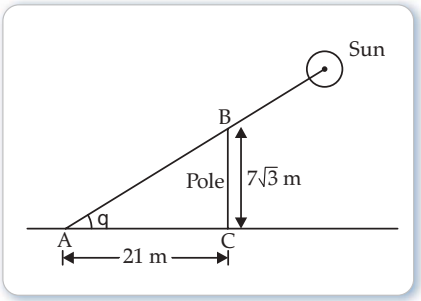

Option (a) is correct

Let the height of the pole be BC which casts a shadow AC on the ground.

Therefore, according to question $AC = 21$ m and $BC = 7\sqrt{3}$.

Let Sun's angle of elevation is θ.

Then according to diagram,

$$\tan\theta = \frac{BC}{AC}$$

$$\Rightarrow \tan\theta = \frac{7\sqrt{3}}{21} = \frac{1}{\sqrt{3}}$$

$$\Rightarrow \tan\theta = \tan 30^\circ \qquad \left(\text{Since } \tan 30^\circ = \frac{1}{\sqrt{3}}\right)$$

$$\Rightarrow \theta = 30^\circ$$

Therefore, the Sun's elevation is 30°.

16. Option (a) is correct.

We know that if the root of a quadratic equation is – 1then the quadratic equation will be satisfied by – 1.

Since $(-1)^2 - 4(-1) - 5 = 1+4-5=0$therefore -1 is a root of $x^2 - 4x - 5 = 0$.

Since $-(-1)^2 - 4(-1) + 5 = -1+4+5 = 8 \neq 0$ therefore -1 is not a root of $-x^2 - 4x + 5 = 0$.

Since$(-1)^2 + 3(-1) + 4 = 1 - 3 + 4 = 2 \neq 0$ therefore -1 is not a root of $x^2 + 3x + 4 = 0$.

Since $(-1)^2 - 5(-1) + 6 = 1 + 5 + 6 = 12 \neq 0$ therefore -1 is not a root of $x^2 - 5x + 6 = 0$.

17. Option (b) is correct

Let d be the distance of the point (3,4) from the origin (0,0).

$$\therefore \quad d = \sqrt{(3-0)^2 + (4-0)^2} = \sqrt{9+16} = \sqrt{25} = 5$$

18. Option (d) is correct

Given, $a = -3$ and $d = -2$

We have to find the seventh term i.e., a_7

$\therefore a_7 = a + (7-1)d$

$= (-3) + 6(-2)$

$= -3 - 12 = -15$

22. Let E be the event "Rasmita will buy a pen if it is good."

Now according to question, the number of all possible outcomes of the experiment = 165

Number of outcomes favourable to $E = 165 - 30 = 135$

$$\therefore P(E) = \frac{135}{165} = \frac{9}{11}$$

26.

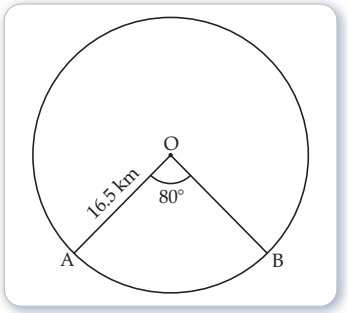

Distance over which light spread i.e., radius $r = 16.5$ km

Angle made by the secto $r = \theta = 80^\circ$.

$\therefore$ The area of the sea over which the ships are warned

$$= \frac{\theta}{360} \times \pi r^2$$

$$= \frac{80}{360} \times 3.14 \times (16.5)^2 = \frac{2}{9} \times 3.14 \times (16.5)^2 = 189.97 \text{km}^2$$

27.(a) The given quadratic polynomial is $x^2 + x - 6$.

To find the zeros of the given polynomial let $x^2 + x - 6 = 0$

$\Rightarrow \quad x^2 + 3x - 2x - 6 = 0$

$\Rightarrow x(x+3) - 2(x+3) = 0$

$\Rightarrow (x+3)(x-2) = 0$

$\Rightarrow x + 3 = 0$ or $x - 2 = 0$

$\Rightarrow \quad x = -3, 2$

According to question let $\alpha = -3$ and $\beta = 2$.

We have to construct a quadratic polynomial whose zeros are $\frac{1}{\alpha}$ and $\frac{1}{\beta}$.

Now the quadratic equation whose zeros are $\frac{1}{\alpha}$ and $\frac{1}{\beta}$ is $(x - \frac{1}{\alpha})(x - \frac{1}{\beta}) = 0$

$$\Rightarrow \quad (x + \frac{1}{3})(x - \frac{1}{2}) = 0$$

$$\Rightarrow \quad x^2 - \frac{1}{6}x - \frac{1}{6} = 0$$

$$\Rightarrow \quad 6x^2 - x - 1 = 0$$

Therefore, the required quadratic polynomial is. $6x^2 - x - 1$.

Alternative method: The quadratic equation is $x^2 + x - 6 = 0$

We know that for reciprocal roots, we only need to replace x by $\frac{1}{x}$ in the given equation.

Therefore, the quadratic equation whose roots are reciprocal roots of $x^2 + x - 6 = 0$ is,

$$\frac{1}{x^2} + \frac{1}{x} - 6 = 0$$

$$\Rightarrow \quad 1 + x - 6x^2 = 0$$

$$\Rightarrow \quad 6x^2 - x - 1 = 0$$

Therefore, the required quadratic polynomial is $6x^2 - x - 1$

OR

(b) The given polynomial is $2x^2 + 3x - 2$.

To find the zeros of the given polynomial let

$2x^2 + 3x - 2 = 0$

$\Rightarrow \quad 2x^2 + 4x - x - 2 = 0$

$\Rightarrow \quad 2x(x+2) - 1(x+2) = 0$

$\Rightarrow \quad (x+2)(2x-1) = 0$

$\Rightarrow \quad x = -2, \frac{1}{2}$

The zeros of the given polynomial are -2 and $\frac{1}{2}$.

Now, $-2 + \frac{1}{2} = \frac{-3}{2} = -\frac{\text{cofficient of } x}{\text{cofficient of } x^2}$

and $-2 \times \frac{1}{2} = -1 = \frac{\text{constant term}}{\text{cofficient of } x^2}$

34. Let the height of the tower be CE and the height of the building be AB. Draw AD || BC . Let. DE = x m.The angle of elevation from the top E of the tower to the top A of the building is 60°and the angle of depression from the bottom C of the tower to the top A of the building is 45°.

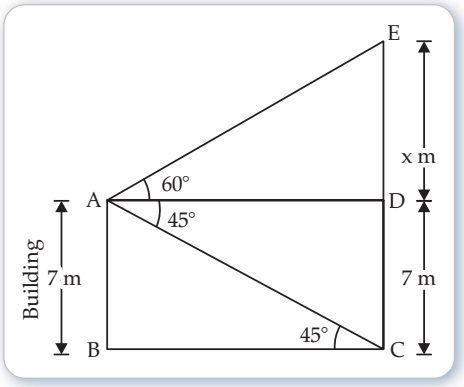

Now according to question, $AB = 7$ m

and $EC = (7 + x)$m.

$\angle DAC = \angle ACB = 45°$ (Alternate interior angles)

In ΔABC, $\tan 45° = \frac{AB}{BC}$

$\Rightarrow \frac{AB}{BC} = 1$

$\Rightarrow BC = AB = 7$ m

Now ABCD is a rectangle,

Therefore, $AD = BC = 7$ m

In ΔADE,

$\tan 60° = \frac{DE}{AD} = \frac{x}{7}$

$\Rightarrow \quad \sqrt{3} = \frac{x}{7}$

$\Rightarrow \quad x = 7\sqrt{3}$

$\therefore$ Height of the tower $EC = 7 + 7\sqrt{3} = 7(1 + \sqrt{3})$

$= 7(1 + 1.732) = 7 \times 2.732 = 19.124$ m

35. Let the number of articles produced be x.

Now according to question, the cost of production of each article is $2x + 3$.

The total cost of production on that day $= x(2x + 3)$

But we have, the total cost of production on that day was ₹90 .

$\therefore \quad x(2x+3) = 90$

$\Rightarrow \quad 2x^2 + 3x - 90 = 0$

$\Rightarrow \quad 2x^2 + 15x - 12x - 90 = 0$

$\Rightarrow \quad x(2x+15) - 6(2x+15) = 0$

$\Rightarrow \quad (2x+15)(x-6) = 0$

$\Rightarrow \quad x = 6, \frac{-15}{2}$

Since the number cannot be negative therefore, $x = 6$. So, the number of articles = 6 and the cost of each article = ₹{(2×6) +3 } = ₹15 .

Outside Delhi Set–3 430/2/3

SECTION–A

1. Option (c) is correct

Explanation:

Total surface area of a cube $= 6 \times (\text{side})^2$

$= 6 \times (20)^2$

$= 6 \times 400^2$

$= 2400 \text{ cm}^2$

9. Option (b) is correct.

Explanation: Any number that ends with zero, must have factors 2 and 5.

Therefore, Answer is $(5 \times 2)^n$

10. Option (a) is correct.

Explanation: $5 \cos A - 4 = 0$

$\cos A = \frac{4}{5}$ Since: $\sin^2 A = 1 - \cos^2 A = 1 - \left(\frac{4}{5}\right)^2 = \frac{3}{5}$

$\tan A = \frac{3}{4}$

14. Option (d) is correct.

Explanation: Given that $-2x + 3y - 9 = 0$, $4x + py + 7 = 0$

For unique solution: $\frac{a_1}{a_2} \neq \frac{b_1}{b_2}$

$\frac{-2}{4} \neq \frac{3}{p}$

$-2p \neq 4 \times 3$

$p \neq -6$

15. Option (c) is correct.

Explanation: $\frac{\text{cosec}^2 A - \cot^2 A}{1 - \sin^2 A} = \frac{1}{\cos^2 A} = \sec^2 A$

23. ***Explanation:***

$231 = 3 \times 7 \times 11$

$396 = 2^2 \times 3^2 \times 11$

L.C.M $= 2^2 \times 3^2 \times 7 \times 11$

$= 2772$

28. ***Explanation:*** Sample Space $= n(S) = 44$ (excluding queen and king cards)

(a) $n(E)$ = Ace of Heart = 1

$$P(E) = \frac{n(E)}{n(S)} = \frac{1}{44}$$

(b) $n(F)$ = Black cards = 22

$$P(F) = \frac{n(F)}{n(S)} = \frac{22}{44} = \frac{1}{2}$$

(c) $n(G)$ = jack of spade = 1

$$P(G) = \frac{n(G)}{n(S)} = \frac{1}{44}$$

31. ***Explanation:*** Let us assume that $5\sqrt{2} - 3$ is an irrational number.

Then we can find integers a and $b (b \neq 0)$ such that

$$5\sqrt{2} - 3 = \frac{a}{b}$$

$$5\sqrt{2} = \frac{a}{b} + 3$$

$$5\sqrt{2} = \frac{a + 3b}{b}$$

$$\sqrt{2} = \frac{a + 3b}{5b}$$

This is a contradiction because the right-hand side is a rational number while given that $\sqrt{2}$ is an irrational.

So, Our assumption that $5\sqrt{2} - 3$ is rational is wrong.

Hence, $5\sqrt{2} - 3$ is an irrational number.

35. ***Explanation:*** Let Breadth = b

Length = $2b+1$

Area of Rectangular plot = length × breadth

$528 \text{ m}^2 = (2b+1) \times b$

$528 \text{ m}^2 = 2b^2 + b$

$2b^2 + b - 528 = 0$

$2b^2 + 33b - 32b - 528 = 0$

$b(2b + 33) - 16(2b + 33) = 0$

$(b - 16)(2b + 33) = 0$

Therefore, $b - 16 = 0$ $\quad$ $2b + 33 = 0$

$b = 16$ $\quad$ $b = \frac{-33}{2}$ (not possible)

So, breadth $= b = 16$ m

Length $= 2b+1 = 2 \times 16 + 1 = 33$ m

Length = 33 m , Breadth = 16 m

❑❑❑

UNIT – I | NUMBER SYSTEM

CHAPTER 1

REAL NUMBERS

REVISION NOTES

➢ **Theorem 1.1 : (Fundamental Theorem of Arithmetic) :** Fundamental theorem of Arithmetic states that "Every composite number can be expressed as a product of prime numbers and this factorisation is unique, apart from the order in which the prime factors occur".
It is also known as a **Unique Factorisation Theorem.**
i.e., Composite number = Product of prime numbers

Scan to know more about this topic
Fundamental theorem of arithmetic

OR

Any integer greater than 1 can either be a prime number or can be written as a unique product of prime numbers.
For example,
(i) $2 \times 11 = 22$ is same as $11 \times 2 = 22$
(ii) 6 can be written as 2×3 or 3×2, where 2 and 3 are prime numbers.
(iii) 15 can be written as 3×5 or 5×3, where 3 and 5 are prime numbers.

☑ *Note:* The prime factorisation of a natural number is unique, except to the order of its factors.
For example, 12 obtained by multiplying the prime numbers 2, 2 and 3 together, $12 = 2 \times 2 \times 3$
We would probably write it as $12 = 2^2 \times 3$

➲ **Example 1: Complete the following factor tree and find the composite number x :**

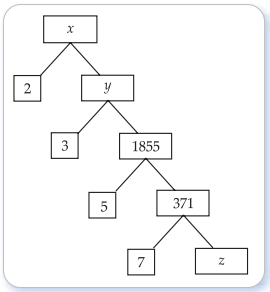

Sol.

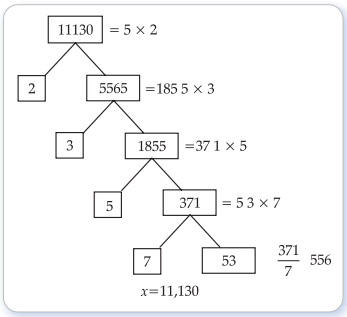

$x = 11130$

➲ **Example 2: Explain whether $3 \times 12 \times 101 + 4$ is a prime number or a composite number.**

Sol. $3 \times 12 \times 101 + 4 = 4(3 \times 3 \times 101 + 1)$
$= 4(909 + 1)$
$= 4(910)$
$= 2 \times 2 \times 2 \times 5 \times 7 \times 13$

As it can be expressed as a product of primes so by fundamental theorem of Arithmetic it is Composite number.

➲ **Example 3: Find the smallest natural number by which 1200 should be multiplied so that the square root of the product is a rational number.**

Sol. Since, $1200 = 4 \times 3 \times (2 \times 5)^2$
$= 2^4 \times 3 \times 5^2$

Hence, the required smallest natural number is 3.

➢ **Prime factorisation method to find HCF and LCM :**
By using Fundamental Theorem of Arithmetic, we shall find the HCF and LCM of given numbers (two or more). This method is known as prime factorisation method. The steps to find LCM and HCF of two given numbers by prime factorisation method are given below :
Step 1. Find all the prime factors of given numbers.
Step 2. HCF of two or more numbers = Product of the smallest power of each common prime factor, involved in the numbers.
Step 3. LCM of two or more numbers = Product of the greatest power of each prime factor, involved in the numbers.

➢ **Relation between HCF and LCM :**
For two positive integers a and b, we have

$$\text{HCF}(a, b) \times \text{LCM}(a, b) = a \times b$$

or $$\text{HCF}(a, b) = \frac{a \times b}{\text{LCM}(a, b)}$$

and $$\text{LCM}(a, b) = \frac{a \times b}{\text{HCF}(a, b)}$$

➲ **Example 4: If two positive integers p and q are written as $p = a^2b^3$ and $q = a^3b$, where a and b are prime numbers then verify LCM $(p, q) \times$ HCF $(p, q) = pq$.**

Sol. Since, $\text{LCM}(p, q) = a^3b^3$
and $\text{HCF}(p, q) = a^2b$
Hence, $\text{LCM}(p, q) \times \text{HCF}(p, q) = a^3b^3 \times a^2b$
$= a^5b^4$
$= a^2b^3 \times a^3b$
$= pq$

➲ **Example 5: Can two numbers have 15 as their HCF and 175 as their LCM ? Give reasons.**

Sol. Since, 15 does not divide 175 and LCM of two numbers should be exactly divisible by their HCF.